# National Testing Agency

| | |
|---|---|
| **Question Paper Name:** | Paper II EHG 7th April 2019 S2 |
| **Subject Name:** | Paper II EHG |
| **Creation Date:** | 2019-04-07 20:23:26 |
| **Duration:** | 180 |
| **Total Marks:** | 390 |
| **Display Marks:** | Yes |

Paper II

| | |
|---|---|
| **Group Number :** | 1 |
| **Group Id :** | 416529183 |
| **Group Maximum Duration :** | 0 |
| **Group Minimum Duration :** | 180 |
| **Revisit allowed for view? :** | No |
| **Revisit allowed for edit? :** | No |
| **Break time:** | 0 |
| **Group Marks:** | 390 |

Mathematics

| | |
|---|---|
| **Section Id :** | 416529343 |
| **Section Number :** | 1 |
| **Section type :** | Online |
| **Mandatory or Optional:** | Mandatory |
| **Number of Questions:** | 30 |
| **Number of Questions to be attempted:** | 30 |
| **Section Marks:** | 120 |
| **Display Number Panel:** | Yes |
| **Group All Questions:** | No |

| | |
|---|---|
| **Sub-Section Number:** | 1 |
| **Sub-Section Id:** | 416529507 |
| **Question Shuffling Allowed :** | Yes |

**Question Number : 1 Question Type : MCQ Option Shuffling : Yes Display Question Number : Yes Single Line Question Option : No Option Orientation : Vertical**

**Correct Marks : 4 Wrong Marks : 1**

The number of elements in the set,

$A \cap B \cap C$

where $A = \{(x, y) \in R \times R : |x| + |y| \geq 1\}$

$B = \{(x, y) \in R \times R : x^2 + y^2 \leq 1\}$

and $C = \{(x, y) \in R \times R : \max\{|x|, |y|\} = 1\}$,

is :

**Options :**

1. 1

2. 2

3. 4

4. infinitely many

**Question Number : 1 Question Type : MCQ Option Shuffling : Yes Display Question Number : Yes Single Line Question Option : No Option Orientation : Vertical**

**Correct Marks : 4 Wrong Marks : 1**

समुच्चय $A \cap B \cap C$, जहाँ

$A = \{(x, y) \in \mathbf{R} \times \mathbf{R} : |x| + |y| \geq 1\}$

$B = \{(x, y) \in \mathbf{R} \times \mathbf{R} : x^2 + y^2 \leq 1\}$

तथा $C = \{(x, y) \in \mathbf{R} \times \mathbf{R} : \max\{|x|, |y|\} = 1\}$,

में अवयवों की संख्या है :

**Options :**

1. 1

2. 2

3. 4

4. अनन्त

**Question Number : 1 Question Type : MCQ Option Shuffling : Yes Display Question Number : Yes Single Line Question Option : No Option Orientation : Vertical**

**Correct Marks : 4 Wrong Marks : 1**

જો

$A = \{(x, y) \in \mathbf{R} \times \mathbf{R} : |x| + |y| \geq 1\}$

$B = \{(x, y) \in \mathbf{R} \times \mathbf{R} : x^2 + y^2 \leq 1\}$ અને

$C = \{(x, y) \in \mathbf{R} \times \mathbf{R} : \max\{|x|, |y|\} = 1\}$

તો ગણ $A \cap B \cap C$ માં સભ્યોની સંખ્યા

_____.

**Options :**

1. 1

2. 2

3. 4

4. અનંત

**Question Number : 2 Question Type : MCQ Option Shuffling : Yes Display Question Number : Yes Single Line Question Option : No Option Orientation : Vertical**

**Correct Marks : 4 Wrong Marks : 1**

Let $u = \frac{-1 + i\sqrt{3}}{2}$ and $z = u - u^2 - 2$. Then the value of $z^4 + 3z^3 + 2z^2 - 11z - 6$ is :

**Options :**

1. $1$

2. $-1$

3. $2$

4. $-2$

**Question Number : 2 Question Type : MCQ Option Shuffling : Yes Display Question Number : Yes Single Line Question Option : No Option Orientation : Vertical**

**Correct Marks : 4 Wrong Marks : 1**

माना $u = \frac{-1 + i\sqrt{3}}{2}$ तथा $z = u - u^2 - 2$ है। तो $z^4 + 3z^3 + 2z^2 - 11z - 6$ का मान है :

**Options :**

1. $1$

2. $-1$

3. $2$

4. $-2$

**Question Number : 2 Question Type : MCQ Option Shuffling : Yes Display Question Number : Yes Single Line Question Option : No Option Orientation : Vertical**

**Correct Marks : 4 Wrong Marks : 1**

ધારો કે $u = \frac{-1 + i\sqrt{3}}{2}$ અને $z = u - u^2 - 2$ છે.

તો $z^4 + 3z^3 + 2z^2 - 11z - 6$ નું મૂલ્ય _____ છે.

**Options :**

1. $1$

2. $-1$

3. $2$

4. $-2$

**Question Number : 3 Question Type : MCQ Option Shuffling : Yes Display Question Number : Yes Single Line Question Option : No Option Orientation : Vertical**

**Correct Marks : 4 Wrong Marks : 1**

Let (a, b) be the solution of the system $[x\ y]\begin{bmatrix}1 & 3\\5 & 1\end{bmatrix}=\begin{bmatrix}2\\1\end{bmatrix}$. If α and β are the roots of the equation $ax^2+2bx-(a+b)=0$, then the equation, whose roots are αβ and $\frac{1}{\alpha}+\frac{1}{\beta}$, is :

**Options :**

1. $12x^2+47x+40=0$

2. $12x^2+17x-40=0$

3. $12x^2-53x+56=0$

4. $9x^2+54x+80=0$

**Question Number : 3 Question Type : MCQ Option Shuffling : Yes Display Question Number : Yes Single Line Question Option : No Option Orientation : Vertical**

**Correct Marks : 4 Wrong Marks : 1**

माना निकाय

$[x\ y]\begin{bmatrix}1 & 3\\5 & 1\end{bmatrix}=\begin{bmatrix}2\\1\end{bmatrix}$

का हल (a, b) है। यदि समीकरण $ax^2+2bx-(a+b)=0$ के मूल α तथा β हैं, तो वह समीकरण, जिसके मूल αβ तथा $\frac{1}{\alpha}+\frac{1}{\beta}$ हैं, है :

**Options :**

1. $12x^2+47x+40=0$

2. $12x^2+17x-40=0$

3. $12x^2 - 53x + 56 = 0$

4. $9x^2 + 54x + 80 = 0$

**Question Number : 3 Question Type : MCQ Option Shuffling : Yes Display Question Number : Yes Single Line Question Option : No Option Orientation : Vertical**

**Correct Marks : 4 Wrong Marks : 1**

ધારો કે $(a, b)$ એ સંહતિ $[x \;\; y]\begin{bmatrix} 1 & 3 \\ 5 & 1 \end{bmatrix} = \begin{bmatrix} 2 \\ 1 \end{bmatrix}$ નો

ઉકેલ છે જો $\alpha$ અને $\beta$ એ સમીકરણ

$ax^2 + 2bx - (a+b) = 0$ નાં બીજ હોય, તો જેનાં

બીજ $\alpha\beta$ અને $\frac{1}{\alpha} + \frac{1}{\beta}$ હોય તેવું સમીકરણ

_____ છે.

**Options :**

1. $12x^2 + 47x + 40 = 0$

2. $12x^2 + 17x - 40 = 0$

3. $12x^2 - 53x + 56 = 0$

4. $9x^2 + 54x + 80 = 0$

**Question Number : 4 Question Type : MCQ Option Shuffling : Yes Display Question Number : Yes Single Line Question Option : No Option Orientation : Vertical**

**Correct Marks : 4 Wrong Marks : 1**

If $A^{20} = \begin{bmatrix} a & b \\ c & d \end{bmatrix}$, where $A = \begin{bmatrix} 1 & 1 \\ 0 & 2 \end{bmatrix}$,

then $a + b + c + d$ is equal to :

**Options :**

1. $2^{19}$

2. $2^{20}$

3. $2^{21}$

4. $2^{22}$

**Question Number : 4 Question Type : MCQ Option Shuffling : Yes Display Question Number : Yes Single Line Question Option : No Option Orientation : Vertical**

**Correct Marks : 4 Wrong Marks : 1**

यदि $A^{20} = \begin{bmatrix} a & b \\ c & d \end{bmatrix}$, जहाँ $A = \begin{bmatrix} 1 & 1 \\ 0 & 2 \end{bmatrix}$ है, तो

$a+b+c+d$ बराबर है :

**Options :**

1. $2^{19}$

2. $2^{20}$

3. $2^{21}$

4. $2^{22}$

**Question Number : 4 Question Type : MCQ Option Shuffling : Yes Display Question Number : Yes Single Line Question Option : No Option Orientation : Vertical**

**Correct Marks : 4 Wrong Marks : 1**

જો $A^{20} = \begin{bmatrix} a & b \\ c & d \end{bmatrix}$ જ્યાં $A = \begin{bmatrix} 1 & 1 \\ 0 & 2 \end{bmatrix}$, તો

$a+b+c+d=$_____.

**Options :**

1. $2^{19}$

2. $2^{20}$

3. $2^{21}$

4. $2^{22}$

**Question Number : 5 Question Type : MCQ Option Shuffling : Yes Display Question Number : Yes Single Line Question Option : No Option Orientation : Vertical**

**Correct Marks : 4 Wrong Marks : 1**

The number of solutions of the equations

$3x-y-z=0$

$-3x+2y+z=0$

$-3x+z=0$

such that $x, y, z$ are non-negative integers

and $x^2+y^2+z^2 \leq 81$ is :

**Options :**

1. 3

2. 7

3. 1

4. 2

**Question Number : 5 Question Type : MCQ Option Shuffling : Yes Display Question Number : Yes Single Line Question Option : No Option Orientation : Vertical**

**Correct Marks : 4 Wrong Marks : 1**

समीकरणों

$3x-y-z=0$

$-3x+2y+z=0$

$-3x+z=0$

के उन हलों की संख्या, जिनमें $x, y, z$ ऋणेत्तर पूर्णांक हैं तथा $x^2+y^2+z^2 \leq 81$ है, है :

**Options :**

1. 3

2. 7

3. 1

4. 2

**Question Number : 5 Question Type : MCQ Option Shuffling : Yes Display Question Number : Yes Single Line Question Option : No Option Orientation : Vertical**

**Correct Marks : 4 Wrong Marks : 1**

સમીકરણો

$3x-y-z=0$

$-3x+2y+z=0$

$-3x+z=0$

નાં, $x, y, z$ અનૃણ પૂર્ણાંકો હોય અને $x^2+y^2+z^2 \leq 81$ હોય તેવા ઉકેલોની સંખ્યા _____ છે.

**Options :**

1. 3

2. 7

3. 1

4. 2

**Question Number : 6 Question Type : MCQ Option Shuffling : Yes Display Question Number : Yes Single Line Question Option : No Option Orientation : Vertical**

**Correct Marks : 4 Wrong Marks : 1**

The number of subsets of {1, 2, ....., 99} containing at least 50 elements is :

**Options :**

1. $2^{99} - 2^{50}$

2. $2^{99} - 2^{49}$

3. $2^{97}$

4. $2^{98}$

**Question Number : 6 Question Type : MCQ Option Shuffling : Yes Display Question Number : Yes Single Line Question Option : No Option Orientation : Vertical**

**Correct Marks : 4 Wrong Marks : 1**

{1, 2, ....., 99} के उन उपसमुच्चयों, जिनमें कम से कम 50 अवयव हों, की संख्या है :

**Options :**

1. $2^{99} - 2^{50}$

2. $2^{99} - 2^{49}$

3. $2^{97}$

4. $2^{98}$

**Question Number : 6 Question Type : MCQ Option Shuffling : Yes Display Question Number : Yes Single Line Question Option : No Option Orientation : Vertical**

**Correct Marks : 4 Wrong Marks : 1**

ગણ {1, 2, ....., 99} ના, ઓછામાં ઓછા 50 સંભ્યો ધરાવતા ઉપગણોની સંખ્યા _____ છે.

**Options :**

1. $2^{99} - 2^{50}$

2. $2^{99} - 2^{49}$

3. $2^{97}$

4. $2^{98}$

**Question Number : 7 Question Type : MCQ Option Shuffling : Yes Display Question Number : Yes Single Line Question Option : No Option Orientation : Vertical**

**Correct Marks : 4 Wrong Marks : 1**

The coefficient of $x^5$ in the expansion of

$(1-x)\left(\frac{x^3-6}{2x^2}\right)^{10}$ is :

**Options :**

1. $405$

2. $\frac{405}{256}$

3. $-\frac{1405}{256}$

4. $-\frac{405}{256}$

**Question Number : 7 Question Type : MCQ Option Shuffling : Yes Display Question Number : Yes Single Line Question Option : No Option Orientation : Vertical**

**Correct Marks : 4 Wrong Marks : 1**

$(1-x)\left(\frac{x^3-6}{2x^2}\right)^{10}$ के प्रसार में $x^5$ का गुणांक है :

**Options :**

1. $405$

2. $\frac{405}{256}$

3. $-\frac{1405}{256}$

4. $-\frac{405}{256}$

**Question Number : 7 Question Type : MCQ Option Shuffling : Yes Display Question Number : Yes Single Line Question Option : No Option Orientation : Vertical**

**Correct Marks : 4 Wrong Marks : 1**

$(1-x)\left(\frac{x^3-6}{2x^2}\right)^{10}$ ના વિસ્તરણમાં $x^5$ નો સહગુણક

_____ છે.

**Options :**

1. 405

2. $\frac{405}{256}$

3. $-\frac{1405}{256}$

4. $-\frac{405}{256}$

**Question Number : 8 Question Type : MCQ Option Shuffling : Yes Display Question Number : Yes Single Line Question Option : No Option Orientation : Vertical**

**Correct Marks : 4 Wrong Marks : 1**

An A.P. having an odd number of terms, has its first, second and middle terms as $-12$, $-7$ and 38 respectively, then the sum of this A.P. is :

**Options :**

1. 896

2. 798

3. 756

4. 710

**Question Number : 8 Question Type : MCQ Option Shuffling : Yes Display Question Number : Yes Single Line Question Option : No Option Orientation : Vertical**

**Correct Marks : 4 Wrong Marks : 1**

एक समान्तर श्रेढ़ी, जिसके पदों की संख्या विषम है, के प्रथम, द्वितीय तथा मध्य पद क्रमशः $-12$, $-7$ तथा 38 हैं, तो इस समान्तर श्रेढ़ी का योगफल है :

**Options :**

1. 896

2. 798

3. 756

4. 710

**Question Number : 8 Question Type : MCQ Option Shuffling : Yes Display Question Number : Yes Single Line Question Option : No Option Orientation : Vertical**

**Correct Marks : 4 Wrong Marks : 1**

જેનાં પદોની સંખ્યા અયુગ્મ હોય તેવી એક સમાંતર શ્રેણી નાં પ્રથમ, દ્વિતીય અને મધ્યમ પદો અનુક્રમે $-12, -7$ અને 38 હોય, તો આ સમાંતર શ્રેણીનો સરવાળો _____ છે.

**Options :**

1. 896

2. 798

3. 756

4. 710

**Question Number : 9 Question Type : MCQ Option Shuffling : Yes Display Question Number : Yes Single Line Question Option : No Option Orientation : Vertical**

**Correct Marks : 4 Wrong Marks : 1**

If $S_n = \sum_{r=1}^{n} T_r = n(n+1)(n+2)(n+3)$,

then $\sum_{r=1}^{10} \frac{1}{T_r}$ is equal to :

**Options :**

1. $\frac{75}{1056}$

2. $\frac{58}{528}$

3. $\frac{65}{528}$

4. $\frac{65}{1056}$

**Question Number : 9 Question Type : MCQ Option Shuffling : Yes Display Question Number : Yes Single Line Question Option : No Option Orientation : Vertical**

**Correct Marks : 4 Wrong Marks : 1**

यदि $S_n = \sum_{r=1}^{n} T_r = n(n+1)(n+2)(n+3)$,

तो $\sum_{r=1}^{10} \frac{1}{T_r}$ बराबर है :

**Options :**

1. $\frac{75}{1056}$

2. $\frac{58}{528}$

3. $\frac{65}{528}$

4. $\frac{65}{1056}$

**Question Number : 9 Question Type : MCQ Option Shuffling : Yes Display Question Number : Yes Single Line Question Option : No Option Orientation : Vertical**

**Correct Marks : 4 Wrong Marks : 1**

જો $S_n = \sum_{r=1}^{n} T_r = n(n+1)(n+2)(n+3)$, ,

તો $\sum_{r=1}^{10} \frac{1}{T_r} =$ _____.

**Options :**

1. $\frac{75}{1056}$

2. $\frac{58}{528}$

3. $\frac{65}{528}$

4. $\frac{65}{1056}$

**Question Number : 10 Question Type : MCQ Option Shuffling : Yes Display Question Number : Yes Single Line Question Option : No Option Orientation : Vertical**

**Correct Marks : 4 Wrong Marks : 1**

If $\lim_{x \to 4} \frac{x^{3/4} - 4^{3/4}}{x^{4/3} - 4^{4/3}} = 9p$, then p is equal to :

**Options :**

1. $(2)^{-11/2}$

2. $(2)^{-31/6}$

3. $(2)^{-29/6}$

4. $(2)^{-9/2}$

**Question Number : 10 Question Type : MCQ Option Shuffling : Yes Display Question Number : Yes Single Line Question Option : No Option Orientation : Vertical**

**Correct Marks : 4 Wrong Marks : 1**

यदि $\lim_{x \to 4} \frac{x^{3/4} - 4^{3/4}}{x^{4/3} - 4^{4/3}} = 9p$, तो p बराबर है :

**Options :**

1. $(2)^{-11/2}$

2. $(2)^{-31/6}$

3. $(2)^{-29/6}$

4. $(2)^{-9/2}$

**Question Number : 10 Question Type : MCQ Option Shuffling : Yes Display Question Number : Yes Single Line Question Option : No Option Orientation : Vertical**

**Correct Marks : 4 Wrong Marks : 1**

જો $\lim_{x \to 4} \frac{x^{3/4} - 4^{3/4}}{x^{4/3} - 4^{4/3}} = 9p$ તો

p = _____.

**Options :**

1. $(2)^{-11/2}$

2. $(2)^{-31/6}$

3. $(2)^{-29/6}$

4. $(2)^{-9/2}$

**Question Number : 11 Question Type : MCQ Option Shuffling : Yes Display Question Number : Yes Single Line Question Option : No Option Orientation : Vertical**

**Correct Marks : 4 Wrong Marks : 1**

Let $f: \mathbf{R} \to \mathbf{R}$ be a differentiable function such that $f(u+v) = f(u) + 2v^2 + 4uv$ for all $u, v \in \mathbf{R}$. If $f(1) = 3$, then the equation of the normal to the curve $y = f(x)$ at the point $\left(\frac{1}{2}, f\left(\frac{1}{2}\right)\right)$ is :

**Options :**

1. $3x + y = 3$

2. $2x - 4y = -5$

3. $2x + 4y = 7$

4. $3x - y = 0$

**Question Number : 11 Question Type : MCQ Option Shuffling : Yes Display Question Number : Yes Single Line Question Option : No Option Orientation : Vertical**

**Correct Marks : 4 Wrong Marks : 1**

माना एक अवकलनीय फलन $f: \mathbf{R} \to \mathbf{R}$ इस प्रकार है कि सभी $u, v \in \mathbf{R}$ के लिए $f(u+v) = f(u) + 2v^2 + 4uv$ है। यदि $f(1) = 3$ है, तो बिन्दु $\left(\frac{1}{2}, f\left(\frac{1}{2}\right)\right)$ पर वक्र $y = f(x)$ के अभिलंब का समीकरण है :

**Options :**

1. $3x + y = 3$

2. $2x-4y=-5$

3. $2x+4y=7$

4. $3x-y=0$

**Question Number : 11 Question Type : MCQ Option Shuffling : Yes Display Question Number : Yes Single Line Question Option : No Option Orientation : Vertical**

**Correct Marks : 4 Wrong Marks : 1**

ધારો કે $f: \mathbf{R} \to \mathbf{R}$ એ એવું વિકલનીય વિધેય છે કે જેથી પ્રત્યેક $u, v \in \mathbf{R}$ માટે $f(u+v)=f(u)+2v^2+4uv$ થાય. જો $f(1)=3$, તો વક્ર $y=f(x)$ ને બિન્દુ $\left(\frac{1}{2}, f\left(\frac{1}{2}\right)\right)$ આગળ અભિલંબનું સમીકરણ _____ છે.

**Options :**

1. $3x+y=3$

2. $2x-4y=-5$

3. $2x+4y=7$

4. $3x-y=0$

**Question Number : 12 Question Type : MCQ Option Shuffling : Yes Display Question Number : Yes Single Line Question Option : No Option Orientation : Vertical**

**Correct Marks : 4 Wrong Marks : 1**

Let $\lambda \in \mathbf{R}$ and

$$f(x)=\begin{cases} |\lambda|\,[x+1], & x<-1 \\ -|\lambda|, & x=-1 \\ [\sin(\pi x)]+2\lambda x, & x>-1 \end{cases}$$

where [t] denotes the greatest integer function. If $f(x)$ is continuous at $x=-1$, then $\lambda$ is equal to :

**Options :**

1. $-1$

2. $-\frac{1}{3}$

3. $0$

4. $\frac{1}{3}$

**Question Number : 12 Question Type : MCQ Option Shuffling : Yes Display Question Number : Yes Single Line Question Option : No Option Orientation : Vertical**

**Correct Marks : 4 Wrong Marks : 1**

माना $\lambda \in \mathbf{R}$ तथा

$$f(x) = \begin{cases} |\lambda|\,[x+1], & x < -1 \\ -|\lambda|, & x = -1 \\ [\sin(\pi x)] + 2\lambda x, & x > -1 \end{cases}$$

जहाँ [t] महत्तम पूर्णांक फलन है। यदि $x = -1$ पर $f(x)$ संतत है, तो $\lambda$ बराबर है :

**Options :**

1. $-1$

2. $-\frac{1}{3}$

3. $0$

4. $\frac{1}{3}$

**Question Number : 12 Question Type : MCQ Option Shuffling : Yes Display Question Number : Yes Single Line Question Option : No Option Orientation : Vertical**

**Correct Marks : 4 Wrong Marks : 1**

ધારો કે $\lambda \in \mathbf{R}$ અને

$$f(x) = \begin{cases} |\lambda|\,[x+1], & x < -1 \\ -|\lambda|, & x = -1 \\ [\sin(\pi x)] + 2\lambda x, & x > -1 \end{cases}$$

જ્યાં [t] એ મહત્તમ પૂર્ણાંક વિધેય દર્શાવે છે. $f(x)$ એ $x = -1$ આગળ સતત હોય તો $\lambda$ _____.

**Options :**

1. $-1$

2. $-\frac{1}{3}$

3. $0$

4. $\frac{1}{3}$

**Question Number : 13 Question Type : MCQ Option Shuffling : Yes Display Question Number : Yes Single Line Question Option : No Option Orientation : Vertical**

**Correct Marks : 4 Wrong Marks : 1**

If the tangent to the curve, $x^2y + \alpha y^2 = \beta$, $(\alpha, \beta \in \mathbf{R})$ at the point $(1, 1)$ on it is $4x + 3y = 7$, then the normal to it at the point $(x_1, -5)$, $x_1 < 0$ on the curve, is :

**Options :**

1. $3x + 4y + 26 = 0$

2. $3x + 4y + 23 = 0$

3. $3x + 20y + 103 = 0$

4. $3x + 20y + 106 = 0$

**Question Number : 13 Question Type : MCQ Option Shuffling : Yes Display Question Number : Yes Single Line Question Option : No Option Orientation : Vertical**

**Correct Marks : 4 Wrong Marks : 1**

यदि वक्र $x^2y + \alpha y^2 = \beta$, $(\alpha, \beta \in \mathbf{R})$ के बिन्दु $(1, 1)$ पर स्पर्शरेखा $4x + 3y = 7$ है, तो वक्र के बिन्दु $(x_1, -5)$, $x_1 < 0$ पर अभिलंब है :

**Options :**

1. $3x + 4y + 26 = 0$

2. $3x + 4y + 23 = 0$

3. $3x + 20y + 103 = 0$

4. $3x + 20y + 106 = 0$

**Question Number : 13 Question Type : MCQ Option Shuffling : Yes Display Question Number : Yes Single Line Question Option : No Option Orientation : Vertical**

**Correct Marks : 4 Wrong Marks : 1**

જો વક્ર $x^2y+\alpha y^2=\beta$ $(\alpha, \beta \in R)$ પરના બિંદુ $(1, 1)$ આગળનો સ્પર્શક $4x+3y=7$ હોય તો તે વક્ર પરના બિંદુ $(x_1, -5)$, $x_1 < 0$ આગળનો અભિલંબ _____ છે.

**Options :**

1. $3x+4y+26=0$

2. $3x+4y+23=0$

3. $3x+20y+103=0$

4. $3x+20y+106=0$

**Question Number : 14 Question Type : MCQ Option Shuffling : Yes Display Question Number : Yes Single Line Question Option : No Option Orientation : Vertical**

**Correct Marks : 4 Wrong Marks : 1**

Let AP and BQ be two vertical poles standing on the horizontal ground at two points A and B respectively. If AP = 16 m, BQ = 22 m and AB = 20 m, then the minimum value (in $m^2$) of $RP^2+RQ^2$, where R is any point on AB, is :

**Options :**

1. 840

2. 940

3. 1048

4. 1148

**Question Number : 14 Question Type : MCQ Option Shuffling : Yes Display Question Number : Yes Single Line Question Option : No Option Orientation : Vertical**

**Correct Marks : 4 Wrong Marks : 1**

माना क्षैतिज धरातल के दो बिन्दुओं A तथा B पर क्रमश: दो खम्भे AP तथा BQ सीधे खड़े हैं। यदि AP = 16 मी, BQ = 22 मी तथा AB = 20 मी हैं, तो $RP^2+RQ^2$, जहाँ R, AB पर कोई बिन्दु है, का न्यूनतम मान (वर्ग मी में) है :

**Options :**

1. 840

2. 940

3. 1048

4. 1148

**Question Number : 14 Question Type : MCQ Option Shuffling : Yes Display Question Number : Yes Single Line Question Option : No Option Orientation : Vertical**

**Correct Marks : 4 Wrong Marks : 1**

ધારો કે એક સમક્ષિતીજ મેદાન પર બે શિરોલંબ થાંભલા AP અને BQ અનુક્રમે બિંદુઓ A અને B આગળ ઉભેલા છે. જો $AP = 16$ m, $BQ = 22$ m અને $AB = 20$ m હોય, તો AB પરના બિંદુ R માટે $RP^2 + RQ^2$ ની ન્યૂનતમ કિંમત (મીટર$^2$ માં ) _____ છે.

**Options :**

1. 840

2. 940

3. 1048

4. 1148

**Question Number : 15 Question Type : MCQ Option Shuffling : Yes Display Question Number : Yes Single Line Question Option : No Option Orientation : Vertical**

**Correct Marks : 4 Wrong Marks : 1**

The integral $\int \frac{2}{e^{2x}-1}\,dx$ is equal to :

(Here C is a constant of integration).

**Options :**

1. $x + \log_e |e^x - e^{-x}| + C$

2. $-x + \log_e |e^x - e^{-x}| + C$

3. $-x + \log_e |e^x + e^{-x}| + C$

4. $x + \log_e |e^x + e^{-x}| + C$

**Question Number : 15 Question Type : MCQ Option Shuffling : Yes Display Question Number : Yes Single Line Question Option : No Option Orientation : Vertical**

**Correct Marks : 4 Wrong Marks : 1**

समाकल $\int \frac{2}{e^{2x}-1}\,dx$ बराबर है :

(यहाँ C एक समाकलन अचर है)

**Options :**

1. $x + \log_e |e^x - e^{-x}| + C$

2. $-x + \log_e |e^x - e^{-x}| + C$

3. $-x + \log_e |e^x + e^{-x}| + C$

4. $x + \log_e |e^x + e^{-x}| + C$

**Question Number : 15 Question Type : MCQ Option Shuffling : Yes Display Question Number : Yes Single Line Question Option : No Option Orientation : Vertical**

**Correct Marks : 4 Wrong Marks : 1**

$\int \frac{2}{e^{2x}-1}\,dx =$ _____.

(અહીં C એ સંકલનનો અચળાંક છે)

**Options :**

1. $x + \log_e |e^x - e^{-x}| + C$

2. $-x + \log_e |e^x - e^{-x}| + C$

3. $-x + \log_e |e^x + e^{-x}| + C$

4. $x + \log_e |e^x + e^{-x}| + C$

**Question Number : 16 Question Type : MCQ Option Shuffling : Yes Display Question Number : Yes Single Line Question Option : No Option Orientation : Vertical**

**Correct Marks : 4 Wrong Marks : 1**

The integral

$$\int_{-\frac{1}{2}}^{\frac{1}{2}} \left(\sin^{-1}(3x - 4x^3) - \cos^{-1}(4x^3 - 3x)\right) dx$$

is equal to :

**Options :**

1. $0$

2. $-\frac{\pi}{2}$

3. $\frac{3\pi}{2}$

4. $\frac{\pi}{2}$

**Question Number : 16 Question Type : MCQ Option Shuffling : Yes Display Question Number : Yes Single Line Question Option : No Option Orientation : Vertical**

**Correct Marks : 4 Wrong Marks : 1**

समाकल

$$\int_{-\frac{1}{2}}^{\frac{1}{2}} \left(\sin^{-1}(3x - 4x^3) - \cos^{-1}(4x^3 - 3x)\right) dx$$

बराबर है :

**Options :**

1. $0$

2. $-\frac{\pi}{2}$

3. $\frac{3\pi}{2}$

4. $\frac{\pi}{2}$

**Question Number : 16 Question Type : MCQ Option Shuffling : Yes Display Question Number : Yes Single Line Question Option : No Option Orientation : Vertical**

**Correct Marks : 4 Wrong Marks : 1**

$$\int_{-\frac{1}{2}}^{\frac{1}{2}} \left(\sin^{-1}(3x - 4x^3) - \cos^{-1}(4x^3 - 3x)\right) dx$$

= _____.

**Options :**

1. $0$

2. $-\frac{\pi}{2}$

3. $\frac{3\pi}{2}$

4. $\frac{\pi}{2}$

**Question Number : 17 Question Type : MCQ Option Shuffling : Yes Display Question Number : Yes Single Line Question Option : No Option Orientation : Vertical**

**Correct Marks : 4 Wrong Marks : 1**

The area (in sq. units) of the region

$A = \left\{(x, y) : 0 \le y \le x \le \sqrt{2 - y}\right\}$ is :

**Options :**

1. $\frac{4\sqrt{2}}{3} - \frac{7}{6}$

2. $\frac{4\sqrt{2}}{3} + \frac{7}{6}$

3. $\frac{2\sqrt{2}}{3} + \frac{5}{6}$

4. $\frac{2\sqrt{2}}{3} - \frac{1}{6}$

**Question Number : 17 Question Type : MCQ Option Shuffling : Yes Display Question Number : Yes Single Line Question Option : No Option Orientation : Vertical**

**Correct Marks : 4 Wrong Marks : 1**

क्षेत्र $A = \left\{(x, y) : 0 \le y \le x \le \sqrt{2 - y}\right\}$ का

क्षेत्रफल (वर्ग इकाइयों में) है :

**Options :**

1. $\frac{4\sqrt{2}}{3} - \frac{7}{6}$

2. $\frac{4\sqrt{2}}{3} + \frac{7}{6}$

3. $\frac{2\sqrt{2}}{3} + \frac{5}{6}$

4. $\frac{2\sqrt{2}}{3} - \frac{1}{6}$

**Question Number : 17 Question Type : MCQ Option Shuffling : Yes Display Question Number : Yes Single Line Question Option : No Option Orientation : Vertical**

**Correct Marks : 4 Wrong Marks : 1**

પ્રદેશ $A = \{(x, y) : 0 \le y \le x \le \sqrt{2 - y}\}$ નું

ક્ષેત્રફળ (ચો. એકમમાં) _____ છે.

**Options :**

1. $\frac{4\sqrt{2}}{3} - \frac{7}{6}$

2. $\frac{4\sqrt{2}}{3} + \frac{7}{6}$

3. $\frac{2\sqrt{2}}{3} + \frac{5}{6}$

4. $\frac{2\sqrt{2}}{3} - \frac{1}{6}$

**Question Number : 18 Question Type : MCQ Option Shuffling : Yes Display Question Number : Yes Single Line Question Option : No Option Orientation : Vertical**

**Correct Marks : 4 Wrong Marks : 1**

Let $y = y(x)$ be the solution of the differential equation $e^y dy = (1 + x + e^y + xe^y)\, dx$ and $y(1) = 0$. Then $y(-3)$ is equal to :

**Options :**

1. $0$

2. $\frac{3}{2}$

3. $\log_e(2)$

4. $\log_e(2) - \frac{3}{2}$

**Question Number : 18 Question Type : MCQ Option Shuffling : Yes Display Question Number : Yes Single Line Question Option : No Option Orientation : Vertical**

**Correct Marks : 4 Wrong Marks : 1**

माना $y = y(x)$ अवकल समीकरण $e^y dy = (1 + x + e^y + xe^y)\, dx$ तथा $y(1) = 0$ का हल है। तो $y(-3)$ बराबर है :

**Options :**

1. $0$

2. $\frac{3}{2}$

3. $\log_e(2)$

4. $\log_e(2) - \frac{3}{2}$

**Question Number : 18 Question Type : MCQ Option Shuffling : Yes Display Question Number : Yes Single Line Question Option : No Option Orientation : Vertical**

**Correct Marks : 4 Wrong Marks : 1**

ધારો કે $y = y(x)$ એ વિકલ સમીકરણ $e^y dy = (1 + x + e^y + xe^y)\, dx$ અને $y(1) = 0$ નો ઉકેલ છે. તો $y(-3) =$ _____.

**Options :**

1. $0$

2. $\frac{3}{2}$

3. $\log_e(2)$

4. $\log_e(2) - \frac{3}{2}$

**Question Number : 19 Question Type : MCQ Option Shuffling : Yes Display Question Number : Yes Single Line Question Option : No Option Orientation : Vertical**

**Correct Marks : 4 Wrong Marks : 1**

If $A_0, A_1, A_2, A_3, A_4$ and $A_5$ are the vertices of a regular hexagon inscribed in a circle of unit radius, then the product of the lengths of the line segments $A_0A_1$, $A_0A_2$ and $A_0A_3$ is :

**Options :**

1. $2\sqrt{2}$

2. $3\sqrt{3}$

3. 6

4. $2\sqrt{3}$

**Question Number : 19 Question Type : MCQ Option Shuffling : Yes Display Question Number : Yes Single Line Question Option : No Option Orientation : Vertical**

**Correct Marks : 4 Wrong Marks : 1**

यदि इकाई त्रिज्या के एक वृत्त के अंतर्गत एक नियमित षटभुज के शीर्ष $A_0, A_1, A_2, A_3, A_4$ तथा $A_5$ हैं, तो रेखाखण्डों $A_0A_1, A_0A_2$ तथा $A_0A_3$ की लम्बाइयों का गुणनफल है :

**Options :**

1. $2\sqrt{2}$

2. $3\sqrt{3}$

3. 6

4. $2\sqrt{3}$

**Question Number : 19 Question Type : MCQ Option Shuffling : Yes Display Question Number : Yes Single Line Question Option : No Option Orientation : Vertical**

**Correct Marks : 4 Wrong Marks : 1**

જો એક એકમ ત્રિજ્યાવાળા વર્તુળમાં અંતર્ગત એક નિયમિત ષટ્કોણ ના શિરોબિંદુઓ $A_0, A_1, A_2, A_3, A_4$ અને $A_5$ હોય, તો રેખાખંડો $A_0A_1, A_0A_2$ અને $A_0A_3$ ની લંબાઇઓનો ગુણાકાર _____ છે.

**Options :**

1. $2\sqrt{2}$

2. $3\sqrt{3}$

3. 6

4. $2\sqrt{3}$

**Question Number : 20 Question Type : MCQ Option Shuffling : Yes Display Question Number : Yes Single Line Question Option : No Option Orientation : Vertical**

**Correct Marks : 4 Wrong Marks : 1**

A line is drawn from a point $P(-4, 3)$ to cut the circle, $x^2+y^2=4$ at the points A and B. Then PA·PB is equal to :

**Options :**

1. 29

2. 27

3. 21

4. 17

**Question Number : 20 Question Type : MCQ Option Shuffling : Yes Display Question Number : Yes Single Line Question Option : No Option Orientation : Vertical**

**Correct Marks : 4 Wrong Marks : 1**

बिन्दु $P(-4, 3)$ से एक रेखा खींची गई है जो वृत्त $x^2+y^2=4$ को बिन्दुओं A तथा B पर काटती है। तो PA·PB बराबर है :

**Options :**

1. 29

2. 27

3. 21

4. 17

**Question Number : 20 Question Type : MCQ Option Shuffling : Yes Display Question Number : Yes Single Line Question Option : No Option Orientation : Vertical**

**Correct Marks : 4 Wrong Marks : 1**

બિંદુ $P(-4, 3)$ માંથી દોરેલ એક રેખા, વર્તુળ $x^2+y^2=4$ ને બિંદુઓ A અને B માં છેદે છે. તો PA·PB = _____.

**Options :**

1. 29

2. 27

3. 21

4. 17

**Question Number : 21 Question Type : MCQ Option Shuffling : Yes Display Question Number : Yes Single Line Question Option : No Option Orientation : Vertical**

**Correct Marks : 4 Wrong Marks : 1**

The normal to the ellipse $\frac{x^2}{16} + \frac{y^2}{36} = 1$ at a point P on the ellipse has slope $\frac{2}{3}$. If this normal intersects the major axis of the ellipse at a point A, then $(PA)^2$ is equal to :

**Options :**

1. $\frac{104}{9}$

2. $\frac{136}{9}$

3. $\frac{88}{9}$

4. $\frac{32}{3}$

**Question Number : 21 Question Type : MCQ Option Shuffling : Yes Display Question Number : Yes Single Line Question Option : No Option Orientation : Vertical**

**Correct Marks : 4 Wrong Marks : 1**

दीर्घवृत्त $\frac{x^2}{16} + \frac{y^2}{36} = 1$ के एक बिन्दु P पर अभिलम्ब की प्रवणता (slope) $\frac{2}{3}$ है। यदि यह अभिलंब दीर्घवृत्त के दीर्घ अक्ष को एक बिन्दु A पर काटता है, तो $(PA)^2$ बराबर है :

**Options :**

1. $\frac{104}{9}$

2. $\frac{136}{9}$

3. $\frac{88}{9}$

4. $\frac{32}{3}$

**Question Number : 21 Question Type : MCQ Option Shuffling : Yes Display Question Number : Yes Single Line Question Option : No Option Orientation : Vertical**

**Correct Marks : 4 Wrong Marks : 1**

ઉપવલય $\frac{x^2}{16} + \frac{y^2}{36} = 1$ પરના બિંદુ P આગળના અભિલંબનો ઢાળ $\frac{2}{3}$ છે. જો આ અભિલંબ ઉપવલયનાં પ્રધાન અક્ષને બિંદુ A માં છેદે, તો $(PA)^2$ = _____.

**Options :**

1. $\frac{104}{9}$

2. $\frac{136}{9}$

3. $\frac{88}{9}$

4. $\frac{32}{3}$

**Question Number : 22 Question Type : MCQ Option Shuffling : Yes Display Question Number : Yes Single Line Question Option : No Option Orientation : Vertical**

**Correct Marks : 4 Wrong Marks : 1**

If tangents are drawn from the point (4, 2) to the hyperbola, $16x^2 - 25y^2 = 400$, then the sum of the reciprocals of the slopes of these tangents is :

**Options :**

1. $\frac{5}{2}$

2. $-\frac{2}{5}$

3. $-\frac{4}{5}$

4. $\frac{4}{5}$

**Question Number : 22 Question Type : MCQ Option Shuffling : Yes Display Question Number : Yes Single Line Question Option : No Option Orientation : Vertical**

**Correct Marks : 4 Wrong Marks : 1**

यदि बिन्दु (4, 2) से अतिपरवलय $16x^2 - 25y^2 = 400$ पर स्पर्शरेखायें खींची गई हैं, तो इन स्पर्शरेखाओं की प्रवणताओं (slopes) के व्युत्क्रमों का योगफल है :

**Options :**

1. $\frac{5}{2}$

2. $-\frac{2}{5}$

3. $-\frac{4}{5}$

4. $\frac{4}{5}$

**Question Number : 22 Question Type : MCQ Option Shuffling : Yes Display Question Number : Yes Single Line Question Option : No Option Orientation : Vertical**

**Correct Marks : 4 Wrong Marks : 1**

જો બિંદુ (4, 2) માંથી અતિવલય $16x^2 - 25y^2 = 400$ ને સ્પર્શકો દોરવામાં આવે, તો આ સ્પર્શકોના ઢાળોના વ્યસ્તોનો સરવાળો _____ છે.

**Options :**

1. $\frac{5}{2}$

2. $-\frac{2}{5}$

3. $-\frac{4}{5}$

4. $\frac{4}{5}$

**Question Number : 23 Question Type : MCQ Option Shuffling : Yes Display Question Number : Yes Single Line Question Option : No Option Orientation : Vertical**

**Correct Marks : 4 Wrong Marks : 1**

A plane passes through the points $(\alpha, 1, 0)$, $(\alpha, 2, 1)$, $(-2, 2, -1)$ and $(1, 1, 0)$ for some $\alpha \in \mathbf{R}$. Then the distance of the point $(1, 1, 1)$ from this plane is :

**Options :**

1. $\frac{1}{\sqrt{22}}$

2. $\frac{5}{\sqrt{11}}$

3. $\frac{3}{\sqrt{22}}$

4. $\frac{2}{\sqrt{11}}$

**Question Number : 23 Question Type : MCQ Option Shuffling : Yes Display Question Number : Yes Single Line Question Option : No Option Orientation : Vertical**

**Correct Marks : 4 Wrong Marks : 1**

किसी $\alpha \in \mathbf{R}$ के लिए एक समतल बिन्दुओं $(\alpha, 1, 0)$, $(\alpha, 2, 1)$, $(-2, 2, -1)$ तथा $(1, 1, 0)$ से होकर जाता है। तो बिन्दु $(1, 1, 1)$ की इस समतल से दूरी है :

**Options :**

1. $\frac{1}{\sqrt{22}}$

2. $\frac{5}{\sqrt{11}}$

3. $\frac{3}{\sqrt{22}}$

4. $\frac{2}{\sqrt{11}}$

**Question Number : 23 Question Type : MCQ Option Shuffling : Yes Display Question Number : Yes Single Line Question Option : No Option Orientation : Vertical**

**Correct Marks : 4 Wrong Marks : 1**

એક સમતલ કોઈક $\alpha \in R$ માટે બિંદુઓ $(\alpha, 1, 0)$, $(\alpha, 2, 1)$, $(-2, 2, -1)$ અને $(1, 1, 0)$ માંથી પસાર થાય છે. તો બિંદુ $(1, 1, 1)$ નું આ સમતલથી અંતર _____ છે.

**Options :**

1. $\frac{1}{\sqrt{22}}$

2. $\frac{5}{\sqrt{11}}$

3. $\frac{3}{\sqrt{22}}$

4. $\frac{2}{\sqrt{11}}$

**Question Number : 24 Question Type : MCQ Option Shuffling : Yes Display Question Number : Yes Single Line Question Option : No Option Orientation : Vertical**

**Correct Marks : 4 Wrong Marks : 1**

Let $\overrightarrow{OA} = \vec{a} = \frac{1}{2}\left(\hat{i} + \hat{j} - 2\hat{k}\right)$,

$\overrightarrow{OC} = \vec{b} = \hat{i} - 2\hat{j} + \hat{k}$ and

$\overrightarrow{OB} = 10\vec{a} + 2\vec{b}$. Let p (in sq. units) be the area of the quadrilateral OABC and q (in sq. units) be the area of the parallelogram with $\overrightarrow{OA}$ and $\overrightarrow{OC}$ as adjacent sides, then $\frac{p}{q}$ is equal to :

**Options :**

1. 3

2. 4

3. 6

4. 8

**Question Number : 24 Question Type : MCQ Option Shuffling : Yes Display Question Number : Yes Single Line Question Option : No Option Orientation : Vertical**

**Correct Marks : 4 Wrong Marks : 1**

माना $\overrightarrow{OA} = \vec{a} = \frac{1}{2}\left(\hat{i} + \hat{j} - 2\hat{k}\right)$,

$\overrightarrow{OC} = \vec{b} = \hat{i} - 2\hat{j} + \hat{k}$ तथा

$\overrightarrow{OB} = 10\vec{a} + 2\vec{b}$ हैं । माना चतुर्भुज OABC का क्षेत्रफल (वर्ग इकाइयों में) p है तथा समांतर चतुर्भुज जिसकी संलग्न भुजाएं $\overrightarrow{OA}$ तथा $\overrightarrow{OC}$ हैं, का क्षेत्रफल (वर्ग इकाइयों में) q है, तो $\frac{p}{q}$ बराबर है :

**Options :**

1. 3

2. 4

3. 6

4. 8

**Question Number : 24 Question Type : MCQ Option Shuffling : Yes Display Question Number : Yes Single Line Question Option : No Option Orientation : Vertical**

**Correct Marks : 4 Wrong Marks : 1**

ધારો કે $\overrightarrow{OA} = \vec{a} = \frac{1}{2}\left(\hat{i} + \hat{j} - 2\hat{k}\right)$,

$\overrightarrow{OC} = \vec{b} = \hat{i} - 2\hat{j} + \hat{k}$ અને

$\overrightarrow{OB} = 10\vec{a} + 2\vec{b}$ છે. જો ચતુષ્કોણ OABC નું ક્ષેત્રફળ p (ચો. એકમમાં) અને જેની પાસપાસેની બાજુઓ $\overrightarrow{OA}$ અને $\overrightarrow{OC}$ હોય તેવા સમાંતરબાજુ ચતુષ્કોણનું ક્ષેત્રફળ q (ચો. એકમમાં) હોય, તો $\frac{p}{q}$ =_____.

**Options :**

1. 3

2. 4

3. 6

4. 8

**Question Number : 25 Question Type : MCQ Option Shuffling : Yes Display Question Number : Yes Single Line Question Option : No Option Orientation : Vertical**

**Correct Marks : 4 Wrong Marks : 1**

A bag contains 8 white and 6 black balls. A ball is drawn at random from the bag, its colour is observed and kept aside (i.e., not returned in the bag). Three additional balls of the same colour as observed are put in the bag. If now two balls are drawn simultaneously at random from the bag, then the probability that these two balls are of different colours, is :

**Options :**

1. $\frac{2}{5}$

2. $\frac{4}{15}$

3. $\frac{7}{25}$

4. $\frac{18}{35}$

**Question Number : 25 Question Type : MCQ Option Shuffling : Yes Display Question Number : Yes Single Line Question Option : No Option Orientation : Vertical**

**Correct Marks : 4 Wrong Marks : 1**

एक थैले में 8 सफेद तथा 6 काली गेंदें हैं। थैले में से एक गेंद यादृच्छया निकाली जाती है, इसका रंग देखकर इसे अलग रख दिया जाता है (अर्थात वापस थैले में नहीं रखा जाता)। देखे गये रंग की तीन अतिरिक्त गेंदें थैले में रख दी जाती हैं। यदि अब थैले में से दो गेंदें यादृच्छया एक साथ निकाली जाती हैं, तो इन दो गेंदों के भिन्न रंग की होने की प्रायिकता है :

**Options :**

1. $\frac{2}{5}$

2. $\frac{4}{15}$

3. $\frac{7}{25}$

4. $\frac{18}{35}$

**Question Number : 25 Question Type : MCQ Option Shuffling : Yes Display Question Number : Yes Single Line Question Option : No Option Orientation : Vertical**

**Correct Marks : 4 Wrong Marks : 1**

એક થેલા માં 8 સફેદ અને 6 કાળા દડા છે. થેલામાંથી એક દડો યાદચ્છિક રીતે પસંદ કરવામાં આવે છે. તેનો રંગ નોંધવામાં આવે છે અને બાજુમાં મૂકવામાં આવે છે (એટલે કે થેલામાં પરત મૂકવામાં આવતો નથી.) નોંધાયેલા રંગના ત્રણ, વધારાના દડાઓ થેલામાં પાછા મૂકવામાં આવે છે. જો હવે થેલામાંથી બે દડા એક સાથે યાદચ્છિક રીતે પસંદ કરવામાં આવે, તો આ બંને દડા ભિન્ન રંગના હોય તેની સંભાવના _____ છે.

**Options :**

1. $\frac{2}{5}$

2. $\frac{4}{15}$

3. $\frac{7}{25}$

4. $\frac{18}{35}$

**Question Number : 26 Question Type : MCQ Option Shuffling : Yes Display Question Number : Yes Single Line Question Option : No Option Orientation : Vertical**

**Correct Marks : 4 Wrong Marks : 1**

A factory has two machines A and B. The machine A produces 60% of the items manufactured while the machine B produces 40% of the items. Further 2% of the items produced by the machine A are defective and 1% of that produced by the machine B are defective. If an item is drawn at random from the manufactured items, then the probability of its being defective is :

**Options :**

1. 0.160

2. 0.052

3. 0.016

4. 0.014

**Question Number : 26 Question Type : MCQ Option Shuffling : Yes Display Question Number : Yes Single Line Question Option : No Option Orientation : Vertical**

**Correct Marks : 4 Wrong Marks : 1**

एक कारखाने में दो मशीनें A तथा B हैं। कुल बनायी गई वस्तुओं में से 60% मशीन A बनाती है, जबकि मशीन B, 40% बनाती है। पुन: मशीन A द्वारा बनायी गई वस्तुओं का 2% त्रुटिपूर्ण हैं तथा मशीन B द्वारा बनायी गई वस्तुओं का 1% त्रुटिपूर्ण हैं। यदि बनायी गई वस्तुओं में से एक वस्तु यादृच्छया निकाली जाती है, तो इसके त्रुटिपूर्ण होने की प्रायिकता है :

**Options :**

1. 0.160

2. 0.052

3. 0.016

4. 0.014

**Question Number : 26 Question Type : MCQ Option Shuffling : Yes Display Question Number : Yes Single Line Question Option : No Option Orientation : Vertical**

**Correct Marks : 4 Wrong Marks : 1**

એક કારખાનામાં બે યંત્રો A અને B છે. યંત્ર A એ નિર્મિત વસ્તુઓના 60% ઉત્પાદન કરે છે. જ્યારે યંત્ર B એ નિર્મિત વસ્તુઓના 40% ઉત્પાદન કરે છે. વધુમાં યંત્ર A દ્વારા ઉત્પાદિત વસ્તુઓમાંથી 2% વસ્તુઓ ખામીયુક્ત છે અને યંત્ર B દ્વારા ઉત્પાદિત વસ્તુઓમાંથી 1% વસ્તુઓ ખામીયુક્ત છે. જો નિર્મિત વસ્તુઓમાંથી એક વસ્તુ યાદચ્છિક રીતે પસંદ કરવામાં આવે, તો તે ખામીયુક્ત હોય તેની સંભાવના _____ છે.

**Options :**

1. 0.160

2. 0.052

3. 0.016

4. 0.014

**Question Number : 27 Question Type : MCQ Option Shuffling : Yes Display Question Number : Yes Single Line Question Option : No Option Orientation : Vertical**

**Correct Marks : 4 Wrong Marks : 1**

The mean deviation about the mean of the data in the following frequency distribution :

| $x$ | 0 | 1 | 2 | 3 |
|---|---|---|---|---|
| frequency | 2 | 5 | 4 | 1 |

is :

**Options :**

1. $\frac{4}{3}$

2. $\frac{13}{18}$

3. $\frac{5}{6}$

4. $\frac{5}{9}$

**Question Number : 27 Question Type : MCQ Option Shuffling : Yes Display Question Number : Yes Single Line Question Option : No Option Orientation : Vertical**

**Correct Marks : 4  Wrong Marks : 1**

बारंबारता बंटन

| $x$ | 0 | 1 | 2 | 3 |
|---|---|---|---|---|
| बारंबारता | 2 | 5 | 4 | 1 |

में आँकड़ों का माध्य के सापेक्ष माध्य विचलन है :

**Options :**

1. $\frac{4}{3}$

2. $\frac{13}{18}$

3. $\frac{5}{6}$

4. $\frac{5}{9}$

**Question Number : 27  Question Type : MCQ  Option Shuffling : Yes  Display Question Number : Yes  Single Line Question Option : No  Option Orientation : Vertical**

**Correct Marks : 4  Wrong Marks : 1**

નીચેના આવૃત્તિ વિતરણમાં માહિતીના મધ્યકથી સરેરાશ વિચલન _____ છે.

| $x$ | 0 | 1 | 2 | 3 |
|---|---|---|---|---|
| આવૃત્તિ | 2 | 5 | 4 | 1 |

**Options :**

1. $\frac{4}{3}$

2. $\frac{13}{18}$

3. $\frac{5}{6}$

4. $\frac{5}{9}$

**Question Number : 28  Question Type : MCQ  Option Shuffling : Yes  Display Question Number : Yes  Single Line Question Option : No  Option Orientation : Vertical**

**Correct Marks : 4  Wrong Marks : 1**

Let $S = \{\theta \in (0, 2\pi) : 2\sin\theta(4\sin\theta - \sin3\theta) = 3\}$.

Then $\sum_{\theta \in S} \tan^2 3\theta$ is equal to :

**Options :**

1. 12

2. 6

3. 4

4. 2

**Question Number : 28 Question Type : MCQ Option Shuffling : Yes Display Question Number : Yes Single Line Question Option : No Option Orientation : Vertical**

**Correct Marks : 4 Wrong Marks : 1**

माना $S = \{\theta \in (0, 2\pi) : 2\sin\theta(4\sin\theta - \sin3\theta) = 3\}$

है, तो $\sum_{\theta \in S} \tan^2 3\theta$ बराबर है :

**Options :**

1. 12

2. 6

3. 4

4. 2

**Question Number : 28 Question Type : MCQ Option Shuffling : Yes Display Question Number : Yes Single Line Question Option : No Option Orientation : Vertical**

**Correct Marks : 4 Wrong Marks : 1**

જો $S = \{\theta \in (0, 2\pi) : 2\sin\theta(4\sin\theta - \sin3\theta) = 3\}$

તો $\sum_{\theta \in S} \tan^2 3\theta$ _____.

**Options :**

1. 12

2. 6

3. 4

4. 2

**Question Number : 29 Question Type : MCQ Option Shuffling : Yes Display Question Number : Yes Single Line Question Option : No Option Orientation : Vertical**

**Correct Marks : 4 Wrong Marks : 1**

Two towers AB and CD are standing on a horizontal plane with points A and C on the plane. If AB = 10 m and the angles of elevation of D from A and B are 60° and 15° respectively, then which of the following (in meters) is not true ?

**Options :**

1. $AC = \frac{5}{2}(\sqrt{3} + 1)$

2. $CD = \frac{5}{2}(3 + \sqrt{3})$

3. $BD = 5\sqrt{3}$

4. $AD = 5(\sqrt{3} + 1)$

**Question Number : 29 Question Type : MCQ Option Shuffling : Yes Display Question Number : Yes Single Line Question Option : No Option Orientation : Vertical**

**Correct Marks : 4 Wrong Marks : 1**

क्षैतिज समतल के बिंदुओं A तथा C पर दो मीनारें AB तथा CD खड़ी हैं। यदि AB = 10 मी तथा D के A तथा B से उन्नयन कोण क्रमश: 60° तथा 15° हैं, तो निम्न में से कौन सा (मी में) सत्य **नहीं** है?

**Options :**

1. $AC = \frac{5}{2}(\sqrt{3} + 1)$

2. $CD = \frac{5}{2}(3 + \sqrt{3})$

3. $BD = 5\sqrt{3}$

4. $AD = 5(\sqrt{3} + 1)$

**Question Number : 29 Question Type : MCQ Option Shuffling : Yes Display Question Number : Yes Single Line Question Option : No Option Orientation : Vertical**

**Correct Marks : 4  Wrong Marks : 1**

એક સમક્ષિતિજ સમતલના બિંદુઓ A અને C આગળ બે ટાવરો AB અને CD ઉભેલા છે જ્યાં ટાવર AB ની ઊંચાઈ 10 m છે. જો બિંદુ D ના, બિંદુઓ A અને B થી ઉત્સેધકોણો અનુક્રમે 60° અને 15° હોય, તો નીચેનામાંથી કયું (મીટરમાં) સાચું નથી?

**Options :**

1. $AC = \frac{5}{2}(\sqrt{3} + 1)$

2. $CD = \frac{5}{2}(3 + \sqrt{3})$

3. $BD = 5\sqrt{3}$

4. $AD = 5(\sqrt{3} + 1)$

**Question Number : 30  Question Type : MCQ  Option Shuffling : Yes  Display Question Number : Yes  Single Line Question Option : No  Option Orientation : Vertical**

**Correct Marks : 4  Wrong Marks : 1**

Which one of the following statements is a tautology ?

**Options :**

1. $p \wedge (\sim(p \wedge q))$

2. $(p \wedge q) \vee (\sim(p \vee q))$

3. $(p \vee q) \wedge (\sim(p \wedge q))$

4. $q \vee (\sim(p \wedge q))$

**Question Number : 30  Question Type : MCQ  Option Shuffling : Yes  Display Question Number : Yes  Single Line Question Option : No  Option Orientation : Vertical**

**Correct Marks : 4  Wrong Marks : 1**

निम्न में से कौन सा कथन एक पुनरुक्ति है?

**Options :**

1. $p \wedge (\sim(p \wedge q))$

2. $(p \wedge q) \vee (\sim(p \vee q))$

3. $(p \vee q) \wedge (\sim(p \wedge q))$

4. $q \vee (\sim(p \wedge q))$

**Question Number : 30 Question Type : MCQ Option Shuffling : Yes Display Question Number : Yes Single Line Question Option : No Option Orientation : Vertical**

**Correct Marks : 4 Wrong Marks : 1**

નીચેનામાંથી કયું વિધાન નિત્યસત્ય છે?

**Options :**

1. $p \wedge (\sim(p \wedge q))$

2. $(p \wedge q) \vee (\sim(p \vee q))$

3. $(p \vee q) \wedge (\sim(p \wedge q))$

4. $q \vee (\sim(p \wedge q))$

Aptitude Test

| | |
|---|---|
| **Section Id :** | 416529344 |
| **Section Number :** | 2 |
| **Section type :** | Online |
| **Mandatory or Optional:** | Mandatory |
| **Number of Questions:** | 8 |
| **Number of Questions to be attempted:** | 8 |
| **Section Marks:** | 200 |
| **Display Number Panel:** | Yes |
| **Group All Questions:** | No |

| | |
|---|---|
| **Sub-Section Number:** | 1 |
| **Sub-Section Id:** | 416529508 |
| **Question Shuffling Allowed :** | Yes |

**Question Type : COMPREHENSION Sub Question Shuffling Allowed : Yes Group Comprehension Questions : No**

**Question Numbers : (31 to 45)**

Question Label : Comprehension

**Sub questions**

**Question Number : 31 Question Type : MCQ Option Shuffling : Yes Display Question Number : Yes Single Line Question Option : No Option Orientation : Vertical**

**Correct Marks : 4 Wrong Marks : 1**

Which one of the following was usually constructed in a chaitya in a Buddhist Monastery ?

**Options :**

1. Linga

2. Nandi

3. Stupa

4. Cross

**Question Number : 32 Question Type : MCQ Option Shuffling : Yes Display Question Number : Yes Single Line Question Option : No Option Orientation : Vertical**

**Correct Marks : 4 Wrong Marks : 1**

The famous Sun Temple is located in which of the following State ?

**Options :**

1. Bihar

2. Odisha

3. Jharkhand

4. Chattisgarh

**Question Number : 33 Question Type : MCQ Option Shuffling : Yes Display Question Number : Yes Single Line Question Option : No Option Orientation : Vertical**

**Correct Marks : 4 Wrong Marks : 1**

The horizontal part of a staircase is known as which of the following ?

**Options :**

1. Riser

2. Tread

3. Rail

4. Baluster

**Question Number : 34 Question Type : MCQ Option Shuffling : Yes Display Question Number : Yes Single Line Question Option : No Option Orientation : Vertical**

**Correct Marks : 4 Wrong Marks : 1**

Where amongst the following are the famous rock cut caves found in India ?

**Options :**

1. Bhopal

2. Allahabad

3. Ellora

4. Bijnor

**Question Number : 35 Question Type : MCQ Option Shuffling : Yes Display Question Number : Yes Single Line Question Option : No Option Orientation : Vertical**

**Correct Marks : 4 Wrong Marks : 1**

Which one of the following colors is considered to be the happiest of colors ?

**Options :**

1. Blue

2. Black

3. Yellow

4. Red

**Question Number : 36 Question Type : MCQ Option Shuffling : Yes Display Question Number : Yes Single Line Question Option : No Option Orientation : Vertical**

**Correct Marks : 4 Wrong Marks : 1**

Who amongst the following designed the Madhya Pradesh Assembly building ?

**Options :**

1. B.V. Doshi

2. Raj Rewal

3. Charles Correa

4. Prem Nath

**Question Number : 37 Question Type : MCQ Option Shuffling : Yes Display Question Number : Yes Single Line Question Option : No Option Orientation : Vertical**

**Correct Marks : 4 Wrong Marks : 1**

Which among the following is the tallest building in Kolkata ?

**Options :**

1. The 48

2. The 42

3. The 45

4. The 46

**Question Number : 38 Question Type : MCQ Option Shuffling : Yes Display Question Number : Yes Single Line Question Option : No Option Orientation : Vertical**

**Correct Marks : 4 Wrong Marks : 1**

The Capitol Complex of Chandigarh is designed by which one of the following architect ?

**Options :**

1. Raj Rewal

2. Charles Correa

3. Le Corbusier

4. B.V. Doshi

**Question Number : 39 Question Type : MCQ Option Shuffling : Yes Display Question Number : Yes Single Line Question Option : No Option Orientation : Vertical**

**Correct Marks : 4 Wrong Marks : 1**

The texture of a baby's skin is which one of the following ?

**Options :**

1. Rough

2. Smooth

3. Corrugated

4. Bumpy

**Question Number : 40 Question Type : MCQ Option Shuffling : Yes Display Question Number : Yes Single Line Question Option : No Option Orientation : Vertical**

**Correct Marks : 4 Wrong Marks : 1**

A gondola is a boat found mainly in the canals of which one of the following cities ?

**Options :**

1. London

2. Paris

3. Venice

4. Frankfurt

**Question Number : 41 Question Type : MCQ Option Shuffling : Yes Display Question Number : Yes Single Line Question Option : No Option Orientation : Vertical**

**Correct Marks : 4 Wrong Marks : 1**

The best shadow less light is found from which of the following direction ?

**Options :**

1. North

2. South

3. East

4. West

**Question Number : 42 Question Type : MCQ Option Shuffling : Yes Display Question Number : Yes Single Line Question Option : No Option Orientation : Vertical**

**Correct Marks : 4 Wrong Marks : 1**

In the Indian product market Ebco is known for the manufacture of which one of the following ?

**Options :**

1. Plywood

2. Glass

3. Architectural hardware

4. Tiles

**Question Number : 43 Question Type : MCQ Option Shuffling : Yes Display Question Number : Yes Single Line Question Option : No Option Orientation : Vertical**

**Correct Marks : 4 Wrong Marks : 1**

What is the thickness of a normal one brick thick wall ?

**Options :**

1. 300 mm
2. 330 mm
3. 230 mm
4. 400 mm

**Question Number : 44 Question Type : MCQ Option Shuffling : Yes Display Question Number : Yes Single Line Question Option : No Option Orientation : Vertical**

**Correct Marks : 4 Wrong Marks : 1**

Which of the following colors is made when red and yellow colors are mixed ?

**Options :**

1. Green
2. Purple
3. Orange
4. Black

**Question Number : 45 Question Type : MCQ Option Shuffling : Yes Display Question Number : Yes Single Line Question Option : No Option Orientation : Vertical**

**Correct Marks : 4 Wrong Marks : 1**

A gutter with a sloping roof is meant for which of the following ?

**Options :**

1. Holding the roof
2. Draining rain water
3. Decoration
4. Protecting windows

**Question Type : COMPREHENSION Sub Question Shuffling Allowed : Yes Group Comprehension Questions : No**
**Question Numbers : (31 to 45)**
Question Label : Comprehension

.

**Sub questions**

**Question Number : 31 Question Type : MCQ Option Shuffling : Yes Display Question Number : Yes Single Line Question Option : No Option Orientation : Vertical**
**Correct Marks : 4 Wrong Marks : 1**

निम्नलिखित में से किसका निर्माण आमतौर पर बौद्ध मठ में चैत्य में किया गया था?

**Options :**

1. लिंग

2. नंदी

3. स्तूप

4. क्रॉस

**Question Number : 32 Question Type : MCQ Option Shuffling : Yes Display Question Number : Yes Single Line Question Option : No Option Orientation : Vertical**
**Correct Marks : 4 Wrong Marks : 1**

प्रसिद्ध सूर्य मंदिर निम्नलिखित में से किस राज्य में स्थित है?

**Options :**

1. बिहार

2. ओडिशा

3. झारखंड

4. छत्तीसगढ़

**Question Number : 33 Question Type : MCQ Option Shuffling : Yes Display Question Number : Yes Single Line Question Option : No Option Orientation : Vertical**
**Correct Marks : 4 Wrong Marks : 1**

सीढ़ी के क्षैतिज भाग को निम्नलिखित में से किसके रूप में जाना जाता है?

**Options :**

1. उठने वाला

2. कदम रखना (ट्रेड)

3. रेल

4. छोटा खंभा (बैलूस्टर)

**Question Number : 34 Question Type : MCQ Option Shuffling : Yes Display Question Number : Yes Single Line Question Option : No Option Orientation : Vertical**

**Correct Marks : 4 Wrong Marks : 1**

भारत में निम्नलिखित में से कौन सी जगह पर प्रसिद्ध रॉक कट गुफाएँ हैं?

**Options :**

1. भोपाल

2. इलाहाबाद

3. एलोरा

4. बिजनौर

**Question Number : 35 Question Type : MCQ Option Shuffling : Yes Display Question Number : Yes Single Line Question Option : No Option Orientation : Vertical**

**Correct Marks : 4 Wrong Marks : 1**

निम्न में से किस रंग को सबसे अधिक खुशी देने वाले रंगों में से एक माना जाता है?

**Options :**

1. नीला

2. काला

3. पीला

4. लाल

**Question Number : 36 Question Type : MCQ Option Shuffling : Yes Display Question Number : Yes Single Line Question Option : No Option Orientation : Vertical**

**Correct Marks : 4 Wrong Marks : 1**

मध्य प्रदेश विधानसभा भवन का डिज़ाइन निम्नलिखित में से किसने डिज़ाइन किया है?

**Options :**

1. बी.वी. दोशी

2. राज रेवाल

3. चार्ल्स कोरीया

4. प्रेम नाथ

**Question Number : 37 Question Type : MCQ Option Shuffling : Yes Display Question Number : Yes Single Line Question Option : No Option Orientation : Vertical**

**Correct Marks : 4 Wrong Marks : 1**

निम्नलिखित में से कौन सी कोलकाता की सबसे ऊँची इमारत है?

**Options :**

1. 48

2. 42

3. 45

4. 46

**Question Number : 38 Question Type : MCQ Option Shuffling : Yes Display Question Number : Yes Single Line Question Option : No Option Orientation : Vertical**

**Correct Marks : 4 Wrong Marks : 1**

चंडीगढ़ का कैपिटल कॉम्प्लेक्स निम्नलिखित में से किस वास्तुकार द्वारा डिज़ाइन किया गया है?

**Options :**

1. राज रेवाल

2. चार्ल्स कोरीया

3. ले कोर्बुसीयर

4. बी.वी. दोशी

**Question Number : 39 Question Type : MCQ Option Shuffling : Yes Display Question Number : Yes Single Line Question Option : No Option Orientation : Vertical**

**Correct Marks : 4 Wrong Marks : 1**

बच्चे की त्वचा की बनावट निम्नलिखित में से कौन सी है?

**Options :**

1. रूखा

2. चिकना

3. नालीदार

4. ऊबड़

**Question Number : 40 Question Type : MCQ Option Shuffling : Yes Display Question Number : Yes Single Line Question Option : No Option Orientation : Vertical**

**Correct Marks : 4 Wrong Marks : 1**

गोंडोला नाव मुख्य रूप से निम्नलिखित में से किस शहर की नहरों में पाई जाने वाली नाव है?

**Options :**

1. लंदन

2. पेरिस

3. वेनिस

4. फ्रैंकफर्ट

**Question Number : 41 Question Type : MCQ Option Shuffling : Yes Display Question Number : Yes Single Line Question Option : No Option Orientation : Vertical**

**Correct Marks : 4 Wrong Marks : 1**

निम्नलिखित में से किस दिशा से सबसे अच्छा छाया बिन प्रकाश पाया जाता है?

**Options :**

1. उत्तर

2. दक्षिण

3. पूर्व

4. पश्चिम

**Question Number : 42 Question Type : MCQ Option Shuffling : Yes Display Question Number : Yes Single Line Question Option : No Option Orientation : Vertical**

**Correct Marks : 4 Wrong Marks : 1**

भारतीय उत्पाद बाज़ार में एबको (Ebco) निम्नलिखित में से किस एक के निर्माण के लिए जाना जाता है?

**Options :**

1. प्लाईवुड

2. ग्लास (काँच)

3. स्थापत्य हार्डवेयर

4. टाइलें

**Question Number : 43 Question Type : MCQ Option Shuffling : Yes Display Question Number : Yes Single Line Question Option : No Option Orientation : Vertical**

**Correct Marks : 4 Wrong Marks : 1**

एक ईंट की सामान्य दीवार की मोटाई कितनी होती है?

**Options :**

1. 300 मि.मी.

2. 330 मि.मी.

3. 230 मि.मी.

4. 400 मि.मी.

**Question Number : 44 Question Type : MCQ Option Shuffling : Yes Display Question Number : Yes Single Line Question Option : No Option Orientation : Vertical**

**Correct Marks : 4 Wrong Marks : 1**

लाल और पीला रंग मिश्रित होने पर निम्नलिखित में से
कौन सा रंग बनता है?

**Options :**

1. हरा

2. बैंगनी

3. नारंगी

4. काला

**Question Number : 45 Question Type : MCQ Option Shuffling : Yes Display Question Number : Yes Single Line Question Option : No Option Orientation : Vertical**

**Correct Marks : 4 Wrong Marks : 1**

ढलान वाली छत के साथ एक नाली का निर्माण
निम्नलिखित में से किसके लिए होता है?

**Options :**

1. छत को पकड़ना

2. बरसाती पानी गिराना

3. सजावट

4. खिड़कियों की सुरक्षा करना

**Question Type : COMPREHENSION Sub Question Shuffling Allowed : Yes Group Comprehension Questions : No**
**Question Numbers : (31 to 45)**
Question Label : Comprehension

.

**Sub questions**

**Question Number : 31 Question Type : MCQ Option Shuffling : Yes Display Question Number : Yes Single Line Question Option : No Option Orientation : Vertical**
**Correct Marks : 4 Wrong Marks : 1**
સામાન્ય રીતે બૌધ્ધ વિહાર (મઠ) નાં ચૈત્યમાં શાનું નિર્માણ કરવામાં આવતું?

**Options :**

1. લીંગ

2. નંદી

3. સ્તૂપ

4. ક્રોસ

**Question Number : 32 Question Type : MCQ Option Shuffling : Yes Display Question Number : Yes Single Line Question Option : No Option Orientation : Vertical**
**Correct Marks : 4 Wrong Marks : 1**
પ્રસિધ્ધ સૂર્ય મંદિર નીચેનામાંથી કયા રાજ્યમાં આવેલ છે?

**Options :**

1. બિહાર

2. ઓરિસ્સા

3. ઝારખંડ

4. છત્તીસગઢ

**Question Number : 33 Question Type : MCQ Option Shuffling : Yes Display Question Number : Yes Single Line Question Option : No Option Orientation : Vertical**

**Correct Marks : 4 Wrong Marks : 1**

નિસરણીનાં સમક્ષિતિજ ભાગને નીચેનામાંથી કેવી રીતે ઓળખવામાં આવે છે?

**Options :**

1. રાઇઝર

2. ટ્રેડ

3. રેલ

4. કઠેરાની થાંભલી

**Question Number : 34 Question Type : MCQ Option Shuffling : Yes Display Question Number : Yes Single Line Question Option : No Option Orientation : Vertical**

**Correct Marks : 4 Wrong Marks : 1**

ખડકમાંથી કોતરેલ ગૂફાઓ ભારતમાં નીચેનામાંથી ક્યાં જોવા મલે છે?

**Options :**

1. ભોપાલ

2. અલ્હાબાદ

3. ઈલોરા

4. બીજનોર

**Question Number : 35 Question Type : MCQ Option Shuffling : Yes Display Question Number : Yes Single Line Question Option : No Option Orientation : Vertical**

**Correct Marks : 4 Wrong Marks : 1**

નીચેનામાંથી ક્યો રંગ આનંદદાયક (ખુશી આપનાર) માનવામાં આવે છે ?

**Options :**

1. વાદળી

2. કાળો

3. પીળો

4. લાલ

**Question Number : 36 Question Type : MCQ Option Shuffling : Yes Display Question Number : Yes Single Line Question Option : No Option Orientation : Vertical**

**Correct Marks : 4 Wrong Marks : 1**

મધ્યપ્રદેશની વિધાનસભાનાં મકાનને નીચેનામાંથી કોણે ડિઝાઈન કર્યું છે?

**Options :**

1. બી.વી. દોશી

2. રાજ રીવાલ

3. ચાર્લ્સ કોરીયા

4. પ્રેમનાથ

**Question Number : 37 Question Type : MCQ Option Shuffling : Yes Display Question Number : Yes Single Line Question Option : No Option Orientation : Vertical**

**Correct Marks : 4 Wrong Marks : 1**

નીચેનામાંથી કયું મકાન કલકત્તામાં ઊંચામાં ઉંચું છે?

**Options :**

1. ધી 48

2. ધી 42

3. ધી 45

4. ધી 46

**Question Number : 38 Question Type : MCQ Option Shuffling : Yes Display Question Number : Yes Single Line Question Option : No Option Orientation : Vertical**

**Correct Marks : 4 Wrong Marks : 1**

નીચેનામાંથી કયા વાસ્તુકારે (સ્થપતિએ) ચંડીગઢનાં કેપીટોલ કોમ્પલેક્સને ડીઝાઇન કર્યું છે?

**Options :**

1. રાજ રેવાલ

2. ચાર્લ્સ કોરીયા

3. લે કોર્બુસીયર

4. બી.વી. દોશી

**Question Number : 39 Question Type : MCQ Option Shuffling : Yes Display Question Number : Yes Single Line Question Option : No Option Orientation : Vertical**

**Correct Marks : 4 Wrong Marks : 1**

બાળકની ત્વચાનું પોત (texture) નીચેનામાંથી કયા પ્રકારનું હોય છે?

**Options :**

1. ખરબચડું (Rough)

2. સુંવાળું (Smooth)

3. કરચલીયુક્ત (Corrugated)

4. ઢીમણાયુક્ત (Bumpy)

**Question Number : 40 Question Type : MCQ Option Shuffling : Yes Display Question Number : Yes Single Line Question Option : No Option Orientation : Vertical**

**Correct Marks : 4 Wrong Marks : 1**

ગોંડાલા કે જે એક હોડી છે તે નીચેનામાંથી કયા શહેરની નહેરોમાં જોવા મળે છે ?

**Options :**

1. લંડન

2. પેરીસ

3. વેનીસ

4. ફ્રેન્કફર્ટ

**Question Number : 41 Question Type : MCQ Option Shuffling : Yes Display Question Number : Yes Single Line Question Option : No Option Orientation : Vertical**

**Correct Marks : 4 Wrong Marks : 1**

નીચેનામાંથી કઈ દિશામાંથી સૌથી સારો છાંયો ઓછા પ્રકાશ સાથે મળે છે?

**Options :**

1. ઉત્તર

2. દક્ષિણ

3. પૂર્વ

4. પશ્ચિમ

**Question Number : 42 Question Type : MCQ Option Shuffling : Yes Display Question Number : Yes Single Line Question Option : No Option Orientation : Vertical**

**Correct Marks : 4 Wrong Marks : 1**

ભારતીય ઉત્પાદન બજારમાં (Ebco) એ નીચેનામાંથી કઈ વસ્તુનાં ઉત્પાદન માટે જાણીતું છે?

**Options :**

1. પ્લાયવુડ

2. કાચ

3. સ્થાપત્ય હાર્ડવેર

4. લાદીઓ (Tiles)

**Question Number : 43 Question Type : MCQ Option Shuffling : Yes Display Question Number : Yes Single Line Question Option : No Option Orientation : Vertical**

**Correct Marks : 4 Wrong Marks : 1**

સામાન્ય રીતે એક ઈંટની જાડી દિવાલની જાડાઈ કેટલી હોય છે?

**Options :**

1. 300 mm

2. 330 mm

3. 230 mm

4. 400 mm

**Question Number : 44 Question Type : MCQ Option Shuffling : Yes Display Question Number : Yes Single Line Question Option : No Option Orientation : Vertical**

**Correct Marks : 4 Wrong Marks : 1**

લાલ અને પીળા રંગોનાં મિશ્રણથી નીચેનામાંથી કયા રંગનું નિર્માણ થાય છે?

**Options :**

1. લીલા

2. જાંબુડીયા

3. નારંગી

4. કાળા

**Question Number : 45 Question Type : MCQ Option Shuffling : Yes Display Question Number : Yes Single Line Question Option : No Option Orientation : Vertical**

**Correct Marks : 4 Wrong Marks : 1**

નાળું (ગટર) કે જે ઢાળ યુક્ત છત સાથે હોય તે નીચેનામાંથી શાને માટે હોય છે?

**Options :**

1. છતને પકડી રાખવા

2. વરસાદનાં પાણીના નીકાલ માટે

3. સજાવટ માટે

4. બારીઓની સુરક્ષા

| | |
|---|---|
| **Sub-Section Number:** | 2 |
| **Sub-Section Id:** | 416529509 |
| **Question Shuffling Allowed :** | Yes |

**Question Type : COMPREHENSION Sub Question Shuffling Allowed : Yes Group Comprehension Questions : No**

**Question Numbers : (46 to 50)**

Question Label : Comprehension

**Directions** : Which one of the answer figures is the correct mirror image of the problem figure with respect to X - X ?

**Sub questions**

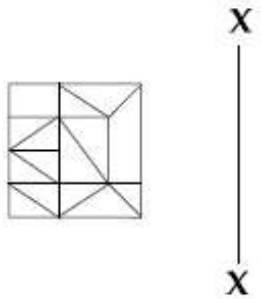

**Question Number : 46 Question Type : MCQ Option Shuffling : Yes Display Question Number : Yes Single Line Question Option : No Option Orientation : Vertical**

**Correct Marks : 4 Wrong Marks : 1**

**Options :**

1. 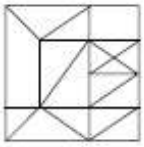

2. 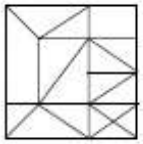

3. 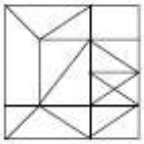

4. 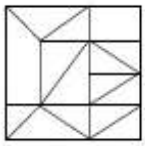

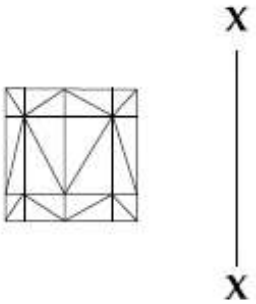

**Question Number : 47 Question Type : MCQ Option Shuffling : Yes Display Question Number : Yes Single Line Question Option : No Option Orientation : Vertical**

**Correct Marks : 4 Wrong Marks : 1**

**Options :**

1. 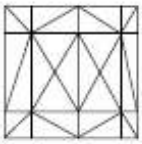

2. 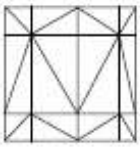

3. 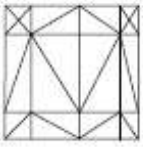

4. 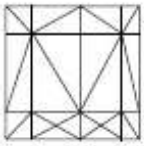

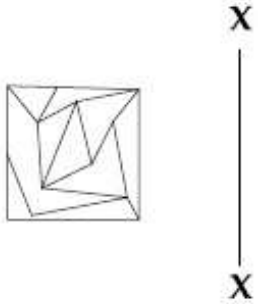

**Question Number : 48 Question Type : MCQ Option Shuffling : Yes Display Question Number : Yes Single Line Question Option : No Option Orientation : Vertical**

**Correct Marks : 4 Wrong Marks : 1**

**Options :**

1. 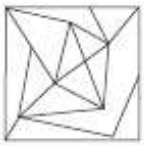

2. 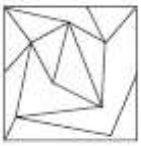

3. 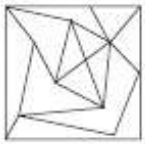

4. 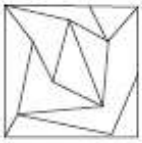

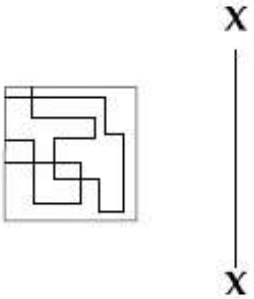

**Question Number : 49 Question Type : MCQ Option Shuffling : Yes Display Question Number : Yes Single Line Question Option : No Option Orientation : Vertical**

**Correct Marks : 4 Wrong Marks : 1**

**Options :**

1. 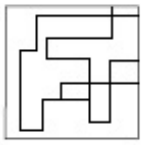

2. 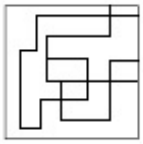

3. 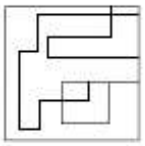

4. 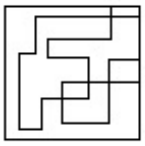

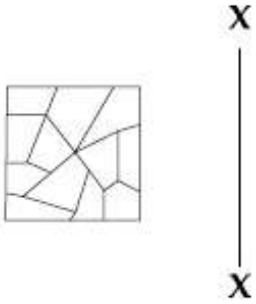

**Question Number : 50  Question Type : MCQ  Option Shuffling : Yes  Display Question Number : Yes  Single Line Question Option : No  Option Orientation : Vertical**

**Correct Marks : 4  Wrong Marks : 1**

**Options :**

1. 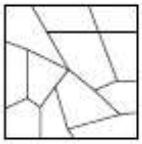

2. 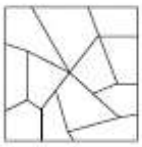

3. 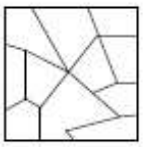

4. 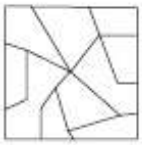

**Question Type : COMPREHENSION  Sub Question Shuffling Allowed : Yes  Group Comprehension Questions : No**

**Question Numbers : (46 to 50)**

Question Label : Comprehension

**निर्देश :** उत्तर आकृतियों में से कौनसी आकृति दी गयी प्रश्न आकृति का X - X से संबंधित सही दर्पण प्रतिबिम्ब है?

**Sub questions**

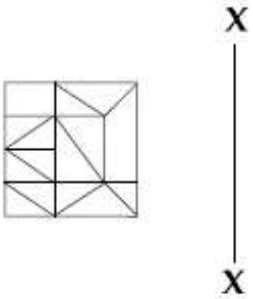

**Question Number : 46  Question Type : MCQ  Option Shuffling : Yes  Display Question Number : Yes  Single Line Question Option : No  Option Orientation : Vertical**

**Correct Marks : 4  Wrong Marks : 1**

**Options :**

1. 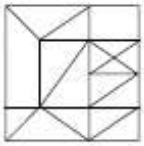

2. 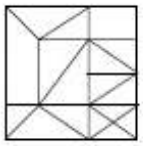

3. 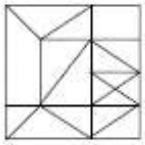

4. 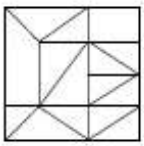

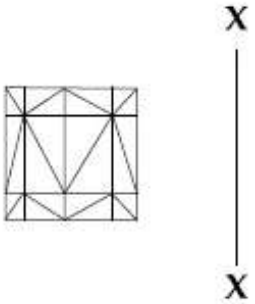

**Question Number : 47  Question Type : MCQ  Option Shuffling : Yes  Display Question Number : Yes  Single Line Question Option : No  Option Orientation : Vertical**

**Correct Marks : 4  Wrong Marks : 1**

**Options :**

1. 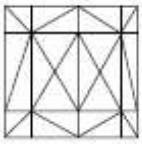

2. 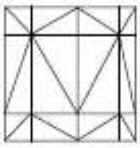

3. 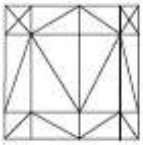

4. 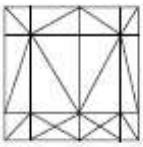

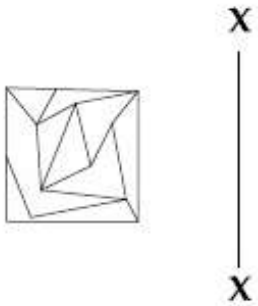

**Question Number : 48 Question Type : MCQ Option Shuffling : Yes Display Question Number : Yes Single Line Question Option : No Option Orientation : Vertical**

**Correct Marks : 4 Wrong Marks : 1**

**Options :**

1. 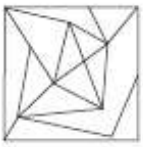

2. 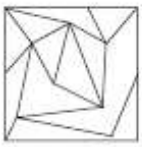

3. 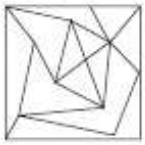

4. 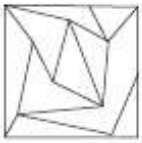

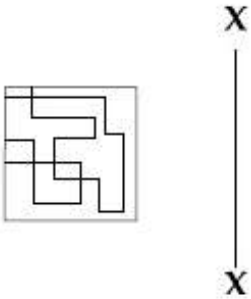

**Question Number : 49 Question Type : MCQ Option Shuffling : Yes Display Question Number : Yes Single Line Question Option : No Option Orientation : Vertical**

**Correct Marks : 4 Wrong Marks : 1**

**Options :**

1. 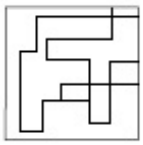

2. 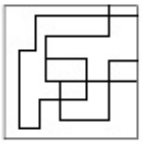

3. 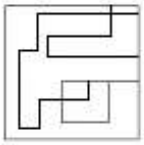

4. 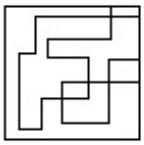

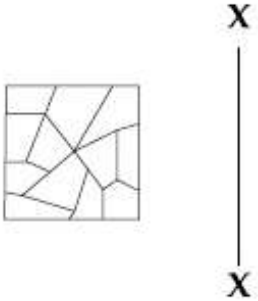

**Question Number : 50 Question Type : MCQ Option Shuffling : Yes Display Question Number : Yes Single Line Question Option : No Option Orientation : Vertical**

**Correct Marks : 4 Wrong Marks : 1**

**Options :**

1. 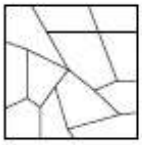

2. 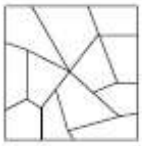

3. 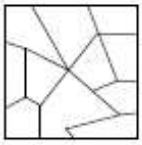

4. 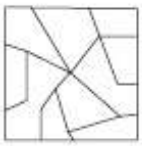

**Question Type : COMPREHENSION  Sub Question Shuffling Allowed : Yes  Group Comprehension Questions : No**
**Question Numbers : (46 to 50)**

Question Label : Comprehension

સૂચના : જવાબ આકૃતિઓમાંથી કઈ આકૃતિ પ્રશ્ન આકૃતિનું X - X ને સાપેક્ષ સાચું દર્પણ પ્રતિબિંબ છે?

**Sub questions**

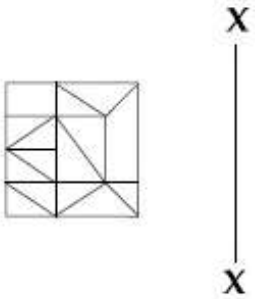

**Question Number : 46  Question Type : MCQ  Option Shuffling : Yes  Display Question Number : Yes  Single Line Question Option : No  Option Orientation : Vertical**
**Correct Marks : 4  Wrong Marks : 1**

**Options :**

1. 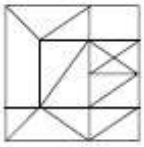

2. 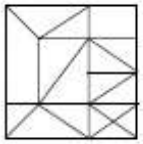

3. 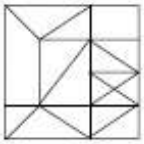

4. 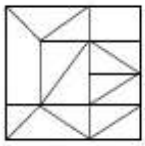

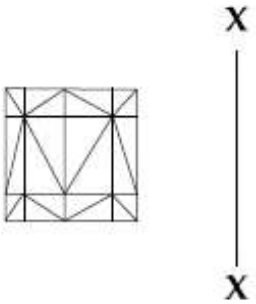

**Question Number : 47 Question Type : MCQ Option Shuffling : Yes Display Question Number : Yes Single Line Question Option : No Option Orientation : Vertical**

**Correct Marks : 4 Wrong Marks : 1**

**Options :**

1. 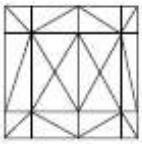

2. 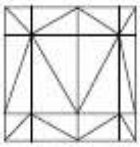

3. 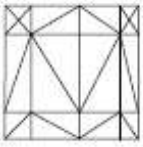

4. 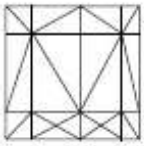

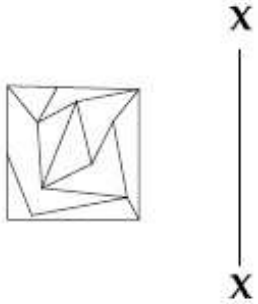

**Question Number : 48 Question Type : MCQ Option Shuffling : Yes Display Question Number : Yes Single Line Question Option : No Option Orientation : Vertical**

**Correct Marks : 4 Wrong Marks : 1**

**Options :**

1. 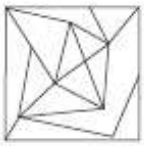

2. 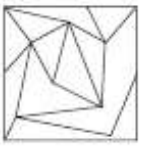

3. 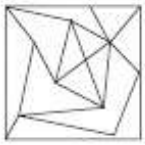

4. 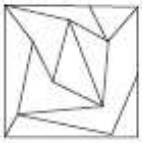

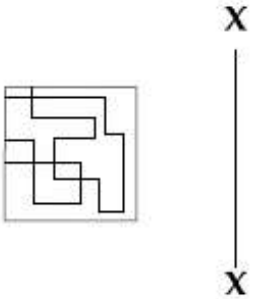

**Question Number : 49 Question Type : MCQ Option Shuffling : Yes Display Question Number : Yes Single Line Question Option : No Option Orientation : Vertical**

**Correct Marks : 4 Wrong Marks : 1**

**Options :**

1. 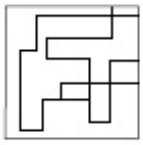

2. 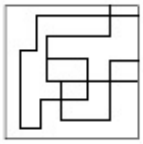

3. 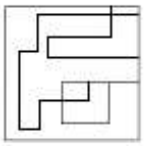

4. 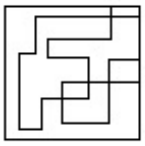

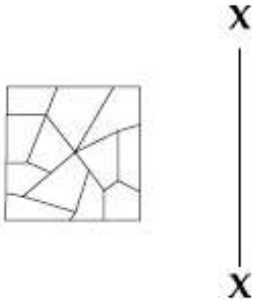

**Question Number : 50  Question Type : MCQ  Option Shuffling : Yes  Display Question Number : Yes  Single Line Question Option : No  Option Orientation : Vertical**

**Correct Marks : 4  Wrong Marks : 1**

**Options :**

1. 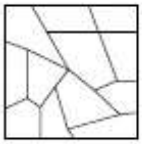

2. 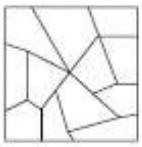

3. 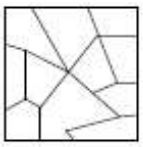

4. 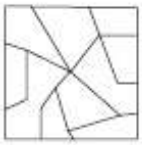

**Sub-Section Number:** 3
**Sub-Section Id:** 416529510
**Question Shuffling Allowed :** Yes

**Question Type : COMPREHENSION Sub Question Shuffling Allowed : Yes Group Comprehension Questions : No**
**Question Numbers : (51 to 55)**
Question Label : Comprehension

**Directions** : Which one of the answer figure will complete the sequence of the three problem figures ?

**Sub questions**

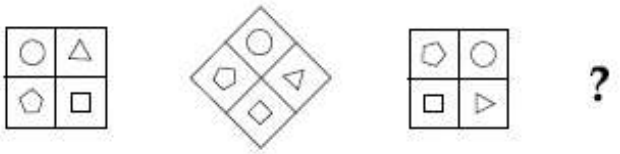

**Question Number : 51 Question Type : MCQ Option Shuffling : Yes Display Question Number : Yes Single Line Question Option : No Option Orientation : Vertical**
**Correct Marks : 4 Wrong Marks : 1**

**Options :**

1. 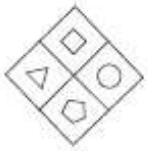

2. 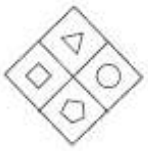

3. 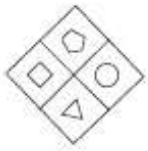

4. 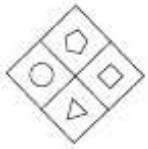

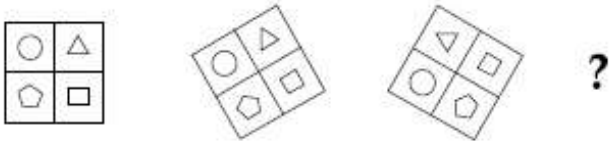

**Question Number : 52 Question Type : MCQ Option Shuffling : Yes Display Question Number : Yes Single Line Question Option : No Option Orientation : Vertical**
**Correct Marks : 4 Wrong Marks : 1**

**Options :**

1. 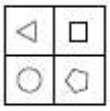

2. 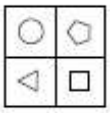

3. 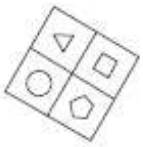

4. 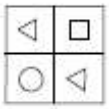

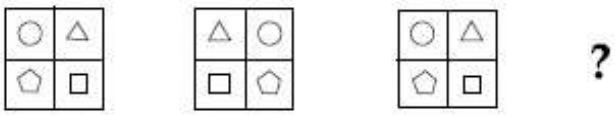

**Question Number : 53 Question Type : MCQ Option Shuffling : Yes Display Question Number : Yes Single Line Question Option : No Option Orientation : Vertical**

**Correct Marks : 4 Wrong Marks : 1**

**Options :**

1. 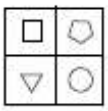

2. 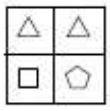

3. 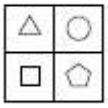

4. 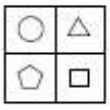

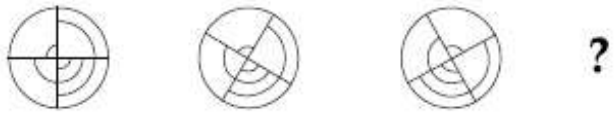

**Question Number : 54 Question Type : MCQ Option Shuffling : Yes Display Question Number : Yes Single Line Question Option : No Option Orientation : Vertical**

**Correct Marks : 4 Wrong Marks : 1**

**Options :**

1. 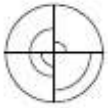

2. 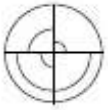

3. 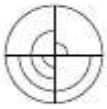

4. 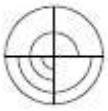

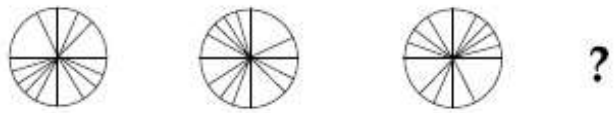

**Question Number : 55 Question Type : MCQ Option Shuffling : Yes Display Question Number : Yes Single Line Question Option : No Option Orientation : Vertical**

**Correct Marks : 4 Wrong Marks : 1**

**Options :**

1. 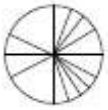

2. 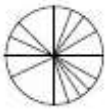

3. 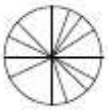

4. 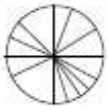

**Question Type : COMPREHENSION Sub Question Shuffling Allowed : Yes Group Comprehension Questions : No**

**Question Numbers : (51 to 55)**

Question Label : Comprehension

**निर्देश :** उत्तर आकृतियों में से कौन सी आकृति को तीन प्रश्न आकृतियों में लगाने से अनुक्रम (sequence) पूरा हो जायेगा?

**Sub questions**

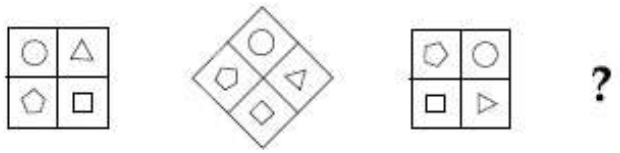

**Question Number : 51 Question Type : MCQ Option Shuffling : Yes Display Question Number : Yes Single Line Question Option : No Option Orientation : Vertical**

**Correct Marks : 4 Wrong Marks : 1**

**Options :**

1. 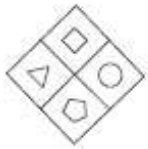

2. 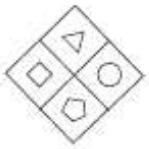

3. 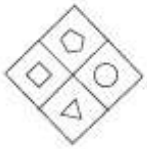

4. 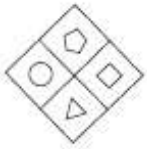

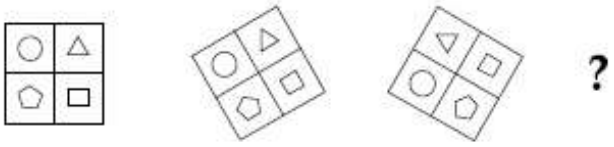

**Question Number : 52 Question Type : MCQ Option Shuffling : Yes Display Question Number : Yes Single Line Question Option : No Option Orientation : Vertical**

**Correct Marks : 4 Wrong Marks : 1**

**Options :**

1. 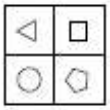

2. 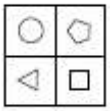

3. 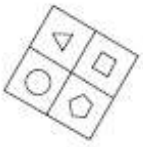

4. 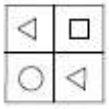

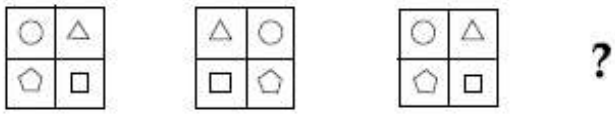

**Question Number : 53 Question Type : MCQ Option Shuffling : Yes Display Question Number : Yes Single Line Question Option : No Option Orientation : Vertical**

**Correct Marks : 4 Wrong Marks : 1**

**Options :**

1. 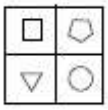

2. 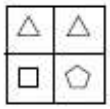

3. 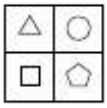

4. 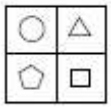

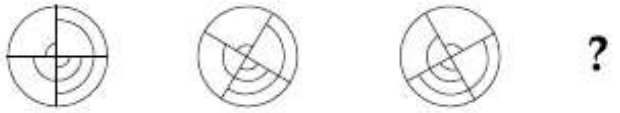

**Question Number : 54 Question Type : MCQ Option Shuffling : Yes Display Question Number : Yes Single Line Question Option : No Option Orientation : Vertical**

**Correct Marks : 4 Wrong Marks : 1**

**Options :**

1. 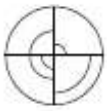

2. 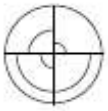

3. 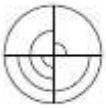

4. 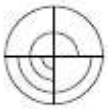

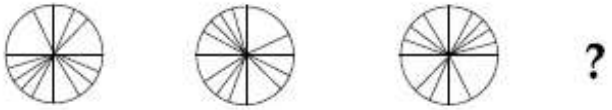

**Question Number : 55 Question Type : MCQ Option Shuffling : Yes Display Question Number : Yes Single Line Question Option : No Option Orientation : Vertical**

**Correct Marks : 4 Wrong Marks : 1**

**Options :**

1. 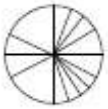

2. 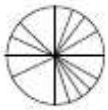

3. 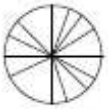

4. 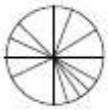

**Question Type : COMPREHENSION Sub Question Shuffling Allowed : Yes Group Comprehension Questions : No**

**Question Numbers : (51 to 55)**

Question Label : Comprehension

સૂચના : જવાબ આકૃતિઓમાંની કઈ આકૃતિ ત્રણ પ્રશ્ન આકૃતિની શ્રેણીની પૂર્ણ કરશે?

**Sub questions**

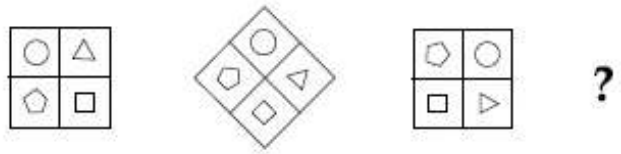

**Question Number : 51 Question Type : MCQ Option Shuffling : Yes Display Question Number : Yes Single Line Question Option : No Option Orientation : Vertical**

**Correct Marks : 4 Wrong Marks : 1**

**Options :**

1. 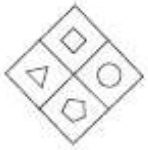

2. 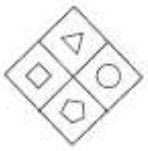

3. 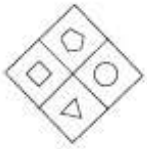

4. 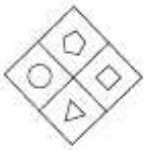

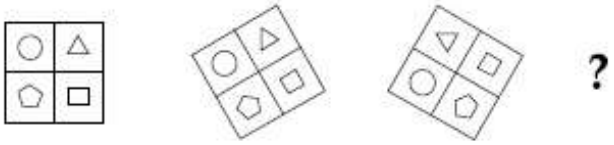

**Question Number : 52 Question Type : MCQ Option Shuffling : Yes Display Question Number : Yes Single Line Question Option : No Option Orientation : Vertical**

**Correct Marks : 4 Wrong Marks : 1**

**Options :**

1. 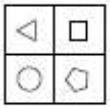

2. 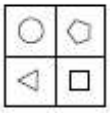

3. 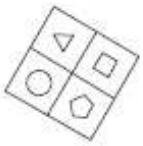

4. 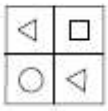

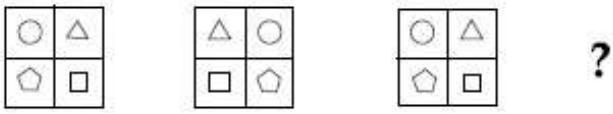

**Question Number : 53 Question Type : MCQ Option Shuffling : Yes Display Question Number : Yes Single Line Question Option : No Option Orientation : Vertical**

**Correct Marks : 4 Wrong Marks : 1**

**Options :**

1. 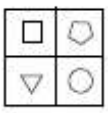

2. 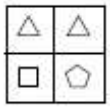

3. 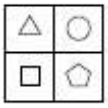

4. 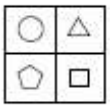

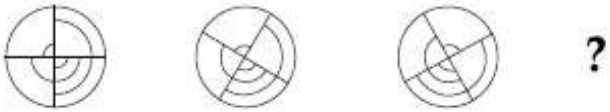

**Question Number : 54 Question Type : MCQ Option Shuffling : Yes Display Question Number : Yes Single Line Question Option : No Option Orientation : Vertical**

**Correct Marks : 4 Wrong Marks : 1**

**Options :**

1. 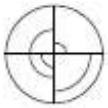

2. 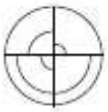

3. 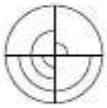

4. 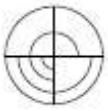

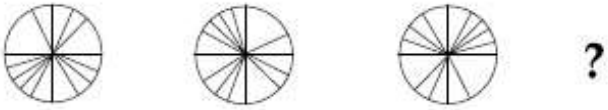

**Question Number : 55 Question Type : MCQ Option Shuffling : Yes Display Question Number : Yes Single Line Question Option : No Option Orientation : Vertical**

**Correct Marks : 4 Wrong Marks : 1**

**Options :**

1. 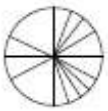

2. 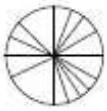

3. 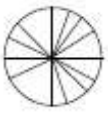

4. 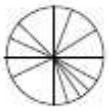

**Sub-Section Number:** 4
**Sub-Section Id:** 416529511
**Question Shuffling Allowed :** Yes

**Question Type : COMPREHENSION Sub Question Shuffling Allowed : Yes Group Comprehension Questions : No**
**Question Numbers : (56 to 60)**
Question Label : Comprehension

**Directions** : The 3D figure shows the view of an object. Identify the correct front view in the direction of the arrow, from amongst the answer figures.

**Sub questions**

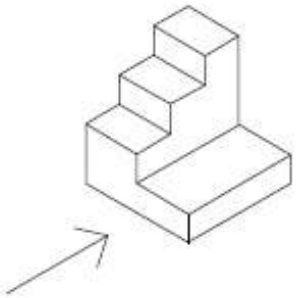

**Question Number : 56 Question Type : MCQ Option Shuffling : Yes Display Question Number : Yes Single Line Question Option : No Option Orientation : Vertical**
**Correct Marks : 4 Wrong Marks : 1**

**Options :**

1. 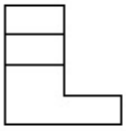

2. 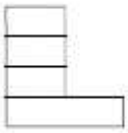

3. 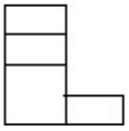

4. 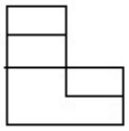

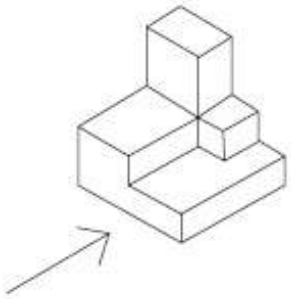

**Question Number : 57 Question Type : MCQ Option Shuffling : Yes Display Question Number : Yes Single Line Question Option : No Option Orientation : Vertical**
**Correct Marks : 4 Wrong Marks : 1**

**Options :**

1. 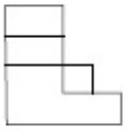

2. 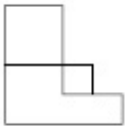

3. 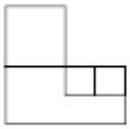

4. 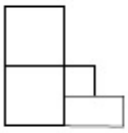

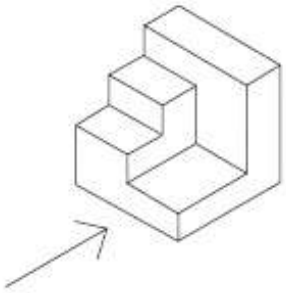

**Question Number : 58 Question Type : MCQ Option Shuffling : Yes Display Question Number : Yes Single Line Question Option : No Option Orientation : Vertical**

**Correct Marks : 4 Wrong Marks : 1**

**Options :**

1. 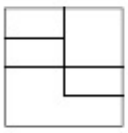

2. 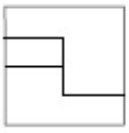

3. 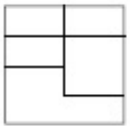

4. 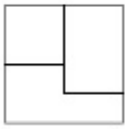

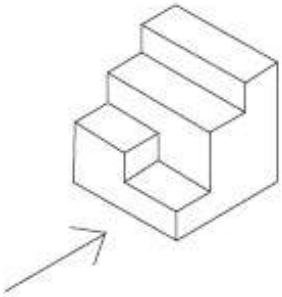

**Question Number : 59 Question Type : MCQ Option Shuffling : Yes Display Question Number : Yes Single Line Question Option : No Option Orientation : Vertical**

**Correct Marks : 4 Wrong Marks : 1**

**Options :**

1. 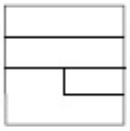

2. 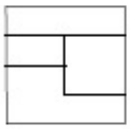

3. 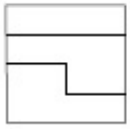

4. 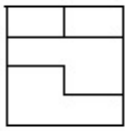

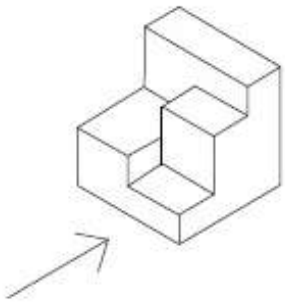

**Question Number : 60 Question Type : MCQ Option Shuffling : Yes Display Question Number : Yes Single Line Question Option : No Option Orientation : Vertical**

**Correct Marks : 4 Wrong Marks : 1**

**Options :**

1. 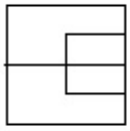

2. 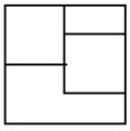

3. 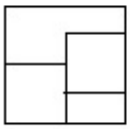

4. 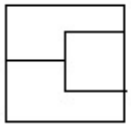

**Question Type : COMPREHENSION  Sub Question Shuffling Allowed : Yes  Group Comprehension Questions : No**
**Question Numbers : (56 to 60)**

Question Label : Comprehension

**निर्देश :** 3D प्रश्न आकृति में एक वस्तु के एक दृश्य को दिखाया गया है। तीर की दिशा में देखते हुए, इसके सम्मुख दृश्य को उत्तर आकृतियों में से पहचानिये।

**Sub questions**

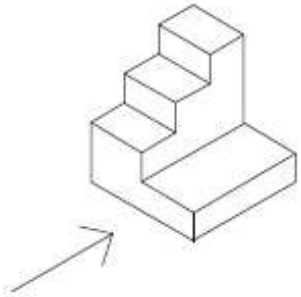

**Question Number : 56  Question Type : MCQ  Option Shuffling : Yes  Display Question Number : Yes  Single Line Question Option : No  Option Orientation : Vertical**
**Correct Marks : 4  Wrong Marks : 1**

**Options :**

1. 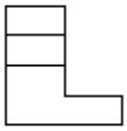

2. 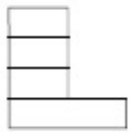

3. 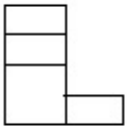

4. 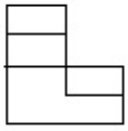

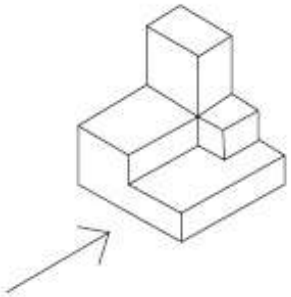

**Question Number : 57 Question Type : MCQ Option Shuffling : Yes Display Question Number : Yes Single Line Question Option : No Option Orientation : Vertical**

**Correct Marks : 4 Wrong Marks : 1**

**Options :**

1. 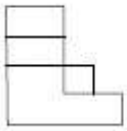

2. 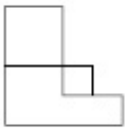

3. 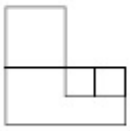

4. 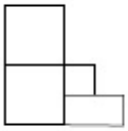

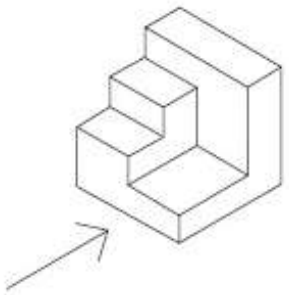

**Question Number : 58 Question Type : MCQ Option Shuffling : Yes Display Question Number : Yes Single Line Question Option : No Option Orientation : Vertical**

**Correct Marks : 4 Wrong Marks : 1**

**Options :**

1. 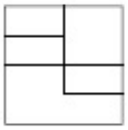

2. 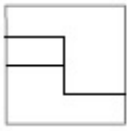

3. 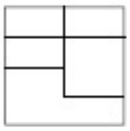

4. 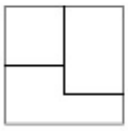

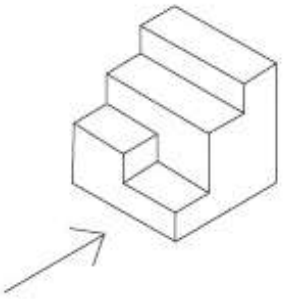

**Question Number : 59  Question Type : MCQ  Option Shuffling : Yes  Display Question Number : Yes  Single Line Question Option : No  Option Orientation : Vertical**

**Correct Marks : 4  Wrong Marks : 1**

**Options :**

1. 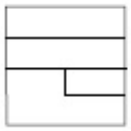

2. 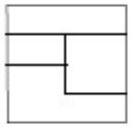

3. 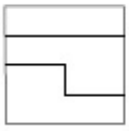

4. 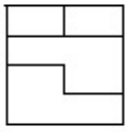

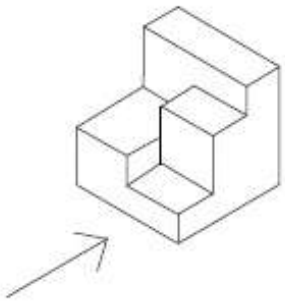

**Question Number : 60  Question Type : MCQ  Option Shuffling : Yes  Display Question Number : Yes  Single Line Question Option : No  Option Orientation : Vertical**

**Correct Marks : 4  Wrong Marks : 1**

**Options :**

1. 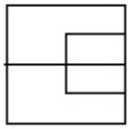

2. 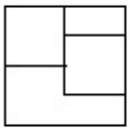

3. 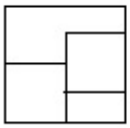

4. 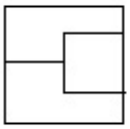

**Question Type : COMPREHENSION  Sub Question Shuffling Allowed : Yes  Group Comprehension Questions : No**
**Question Numbers : (56 to 60)**

Question Label : Comprehension

સૂચના : 3 - D આકૃતિ એક પદાર્થનું દૃશ્ય બતાવે છે.  તીરની દિશામાં જોતાં મળતું સાચું સન્મુખ દૃશ્ય જવાબ આકૃતિઓમાંથી નક્કી કરો.

**Sub questions**

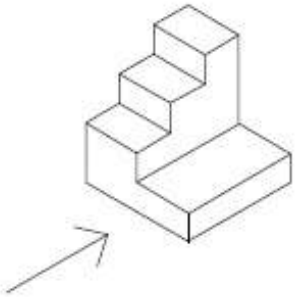

**Question Number : 56  Question Type : MCQ  Option Shuffling : Yes  Display Question Number : Yes  Single Line Question Option : No  Option Orientation : Vertical**
**Correct Marks : 4  Wrong Marks : 1**

**Options :**

1. 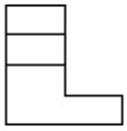

2. 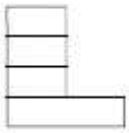

3. 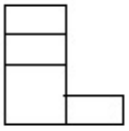

4. 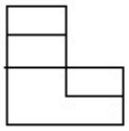

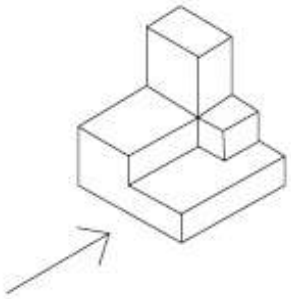

**Question Number : 57 Question Type : MCQ Option Shuffling : Yes Display Question Number : Yes Single Line Question Option : No Option Orientation : Vertical**

**Correct Marks : 4 Wrong Marks : 1**

**Options :**

1. 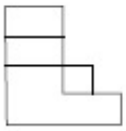

2. 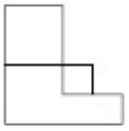

3. 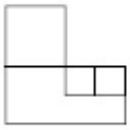

4. 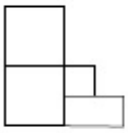

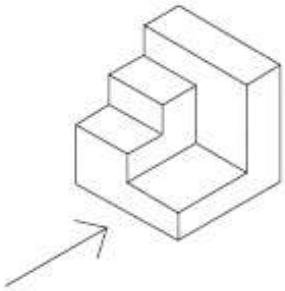

**Question Number : 58 Question Type : MCQ Option Shuffling : Yes Display Question Number : Yes Single Line Question Option : No Option Orientation : Vertical**

**Correct Marks : 4 Wrong Marks : 1**

**Options :**

1. 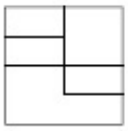

2. 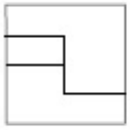

3. 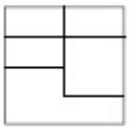

4. 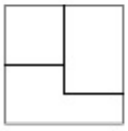

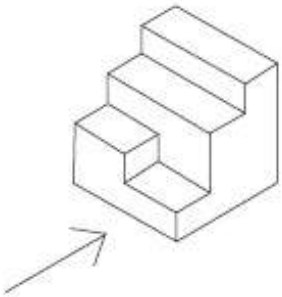

**Question Number : 59 Question Type : MCQ Option Shuffling : Yes Display Question Number : Yes Single Line Question Option : No Option Orientation : Vertical**

**Correct Marks : 4 Wrong Marks : 1**

**Options :**

1. 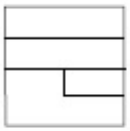

2. 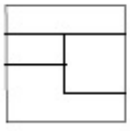

3. 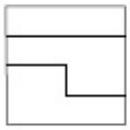

4. 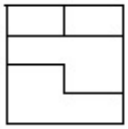

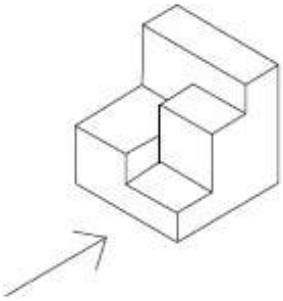

**Question Number : 60 Question Type : MCQ Option Shuffling : Yes Display Question Number : Yes Single Line Question Option : No Option Orientation : Vertical**

**Correct Marks : 4 Wrong Marks : 1**

**Options :**

1. 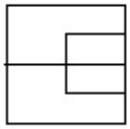

2. 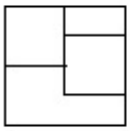

3. 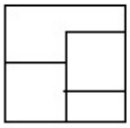

4. 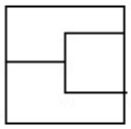

| | |
|---|---|
| **Sub-Section Number:** | 5 |
| **Sub-Section Id:** | 416529512 |
| **Question Shuffling Allowed :** | Yes |

**Question Type : COMPREHENSION Sub Question Shuffling Allowed : Yes Group Comprehension Questions : No**

**Question Numbers : (61 to 65)**

Question Label : Comprehension

Directions : One of the following answer figures is hidden in the problem figure in the same size and direction. Select the correct one.

**Sub questions**

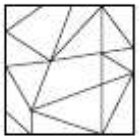

**Question Number : 61 Question Type : MCQ Option Shuffling : Yes Display Question Number : Yes Single Line Question Option : No Option Orientation : Vertical**

**Correct Marks : 4 Wrong Marks : 1**

**Options :**

1. 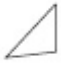

2. 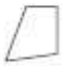

3. 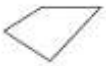

4. 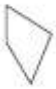

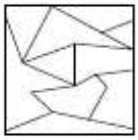

**Question Number : 62 Question Type : MCQ Option Shuffling : Yes Display Question Number : Yes Single Line Question Option : No Option Orientation : Vertical**

**Correct Marks : 4 Wrong Marks : 1**

**Options :**

1. 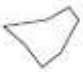

2. 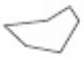

3. 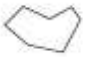

4. 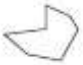

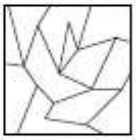

**Question Number : 63 Question Type : MCQ Option Shuffling : Yes Display Question Number : Yes Single Line Question Option : No Option Orientation : Vertical**

**Correct Marks : 4 Wrong Marks : 1**

**Options :**

1. 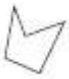

2. 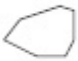

3. 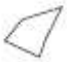

4. 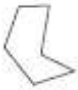

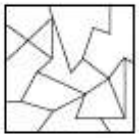

**Question Number : 64 Question Type : MCQ Option Shuffling : Yes Display Question Number : Yes Single Line Question Option : No Option Orientation : Vertical**

**Correct Marks : 4 Wrong Marks : 1**

**Options :**

1. 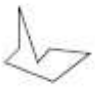

2. 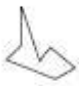

3. 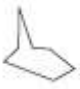

4. 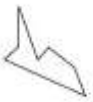

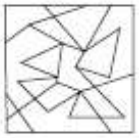

**Question Number : 65 Question Type : MCQ Option Shuffling : Yes Display Question Number : Yes Single Line Question Option : No Option Orientation : Vertical**

**Correct Marks : 4 Wrong Marks : 1**

**Options :**

1. 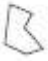

2. 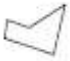

3. 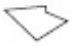

4. 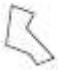

**Question Type : COMPREHENSION  Sub Question Shuffling Allowed : Yes  Group Comprehension Questions : No**
**Question Numbers : (61 to 65)**

Question Label : Comprehension

**निर्देश :** नीचे दी गयी उत्तर आकृतियों में से एक आकृति माप और दिशा में समान रूप से प्रश्न आकृति में छुपी है। कौन सी सही है, चुनिए।

**Sub questions**

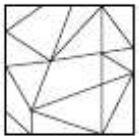

**Question Number : 61  Question Type : MCQ  Option Shuffling : Yes  Display Question Number : Yes  Single Line Question Option : No  Option Orientation : Vertical**
**Correct Marks : 4  Wrong Marks : 1**

**Options :**

1. 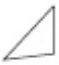

2. 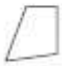

3. 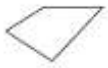

4. 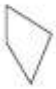

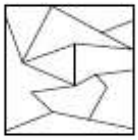

**Question Number : 62  Question Type : MCQ  Option Shuffling : Yes  Display Question Number : Yes  Single Line Question Option : No  Option Orientation : Vertical**
**Correct Marks : 4  Wrong Marks : 1**

**Options :**

1. 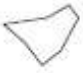

2. 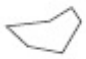

3. 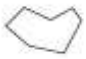

4. 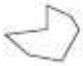

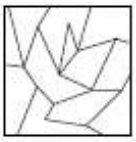

**Question Number : 63 Question Type : MCQ Option Shuffling : Yes Display Question Number : Yes Single Line Question Option : No Option Orientation : Vertical**

**Correct Marks : 4 Wrong Marks : 1**

**Options :**

1. 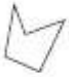

2. 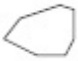

3. 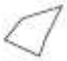

4. 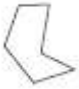

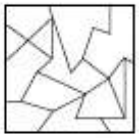

**Question Number : 64 Question Type : MCQ Option Shuffling : Yes Display Question Number : Yes Single Line Question Option : No Option Orientation : Vertical**

**Correct Marks : 4 Wrong Marks : 1**

**Options :**

1. 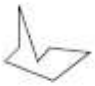

2. 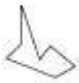

3. 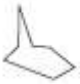

4. 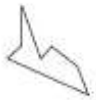

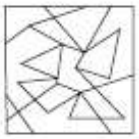

**Question Number : 65 Question Type : MCQ Option Shuffling : Yes Display Question Number : Yes Single Line Question Option : No Option Orientation : Vertical**

**Correct Marks : 4 Wrong Marks : 1**

**Options :**

1. 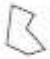

2. 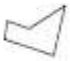

3. 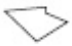

4. 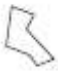

**Question Type : COMPREHENSION Sub Question Shuffling Allowed : Yes Group Comprehension Questions : No**

**Question Numbers : (61 to 65)**

Question Label : Comprehension

સૂચના : જવાબ આકૃતિઓમાંની એક આકૃતિ એજ કદ અને દિશા સાથે પ્રશ્ન આકૃતિમાં છુપાયેલ છે. સાચો જવાબ નક્કી કરો.

**Sub questions**

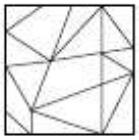

**Question Number : 61 Question Type : MCQ Option Shuffling : Yes Display Question Number : Yes Single Line Question Option : No Option Orientation : Vertical**

**Correct Marks : 4 Wrong Marks : 1**

**Options :**

1. 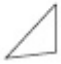

2. 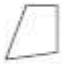

3. 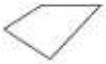

4. 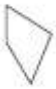

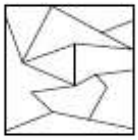

**Question Number : 62 Question Type : MCQ Option Shuffling : Yes Display Question Number : Yes Single Line Question Option : No Option Orientation : Vertical**

**Correct Marks : 4 Wrong Marks : 1**

**Options :**

1. 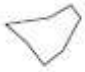

2. 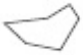

3. 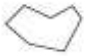

4. 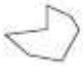

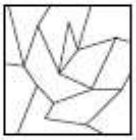

**Question Number : 63 Question Type : MCQ Option Shuffling : Yes Display Question Number : Yes Single Line Question Option : No Option Orientation : Vertical**

**Correct Marks : 4 Wrong Marks : 1**

**Options :**

1. 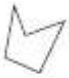

2. 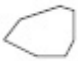

3. 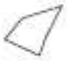

4. 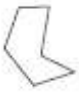

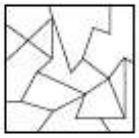

**Question Number : 64 Question Type : MCQ Option Shuffling : Yes Display Question Number : Yes Single Line Question Option : No Option Orientation : Vertical**

**Correct Marks : 4 Wrong Marks : 1**

**Options :**

1. 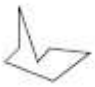

2. 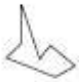

3. 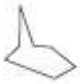

4. 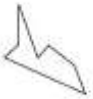

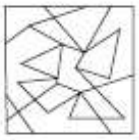

**Question Number : 65 Question Type : MCQ Option Shuffling : Yes Display Question Number : Yes Single Line Question Option : No Option Orientation : Vertical**

**Correct Marks : 4 Wrong Marks : 1**

**Options :**

1. 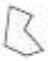

2. 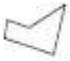

3. 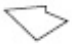

4. 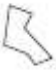

| | |
|---|---|
| **Sub-Section Number:** | 6 |
| **Sub-Section Id:** | 416529513 |
| **Question Shuffling Allowed :** | Yes |

**Question Type : COMPREHENSION Sub Question Shuffling Allowed : Yes Group Comprehension Questions : No**

**Question Numbers : (66 to 70)**

Question Label : Comprehension

**Directions** : The 3D figure shows the view of an object. Identify the correct top view from amongst the answer figures.

**Sub questions**

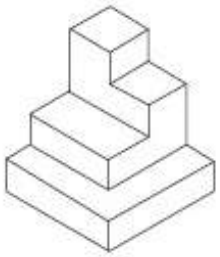

**Question Number : 66 Question Type : MCQ Option Shuffling : Yes Display Question Number : Yes Single Line Question Option : No Option Orientation : Vertical**

**Correct Marks : 4 Wrong Marks : 1**

**Options :**

1. 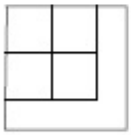

2. 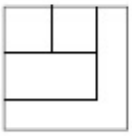

3. 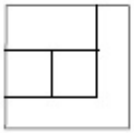

4. 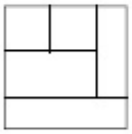

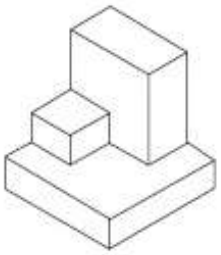

**Question Number : 67 Question Type : MCQ Option Shuffling : Yes Display Question Number : Yes Single Line Question Option : No Option Orientation : Vertical**

**Correct Marks : 4 Wrong Marks : 1**

**Options :**

1. 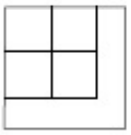

2. 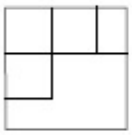

3. 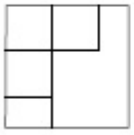

4. 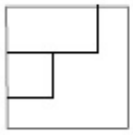

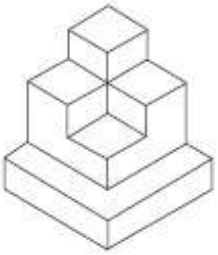

**Question Number : 68 Question Type : MCQ Option Shuffling : Yes Display Question Number : Yes Single Line Question Option : No Option Orientation : Vertical**

**Correct Marks : 4 Wrong Marks : 1**

**Options :**

1. 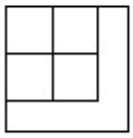

2. 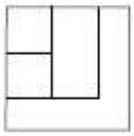

3. 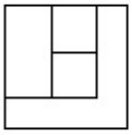

4. 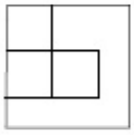

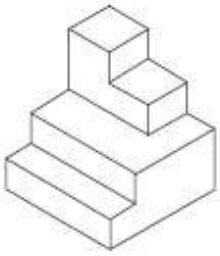

**Question Number : 69 Question Type : MCQ Option Shuffling : Yes Display Question Number : Yes Single Line Question Option : No Option Orientation : Vertical**

**Correct Marks : 4 Wrong Marks : 1**

**Options :**

1. 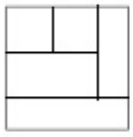

2. 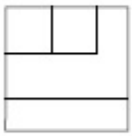

3. 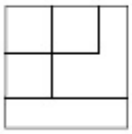

4. 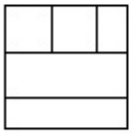

**Question Number : 70 Question Type : MCQ Option Shuffling : Yes Display Question Number : Yes Single Line Question Option : No Option Orientation : Vertical**

**Correct Marks : 4 Wrong Marks : 1**

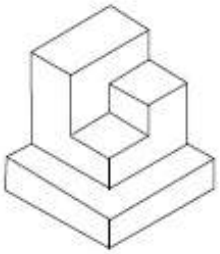

**Options :**

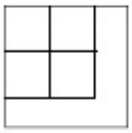

1.

2. 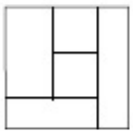

3. 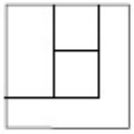

4. 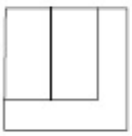

**Question Type : COMPREHENSION Sub Question Shuffling Allowed : Yes Group Comprehension Questions : No**

**Question Numbers : (66 to 70)**

Question Label : Comprehension

**निर्देश** : 3D प्रश्न आकृति में एक वस्तु के एक दृश्य को दिखाया गया है। इसका सही ऊपरी दृश्य, उत्तर आकृतियों में से पहचानिये।

**Sub questions**

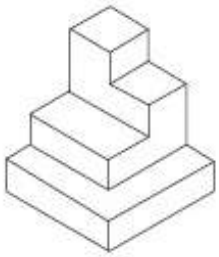

**Question Number : 66 Question Type : MCQ Option Shuffling : Yes Display Question Number : Yes Single Line Question Option : No Option Orientation : Vertical**

**Correct Marks : 4 Wrong Marks : 1**

**Options :**

1. 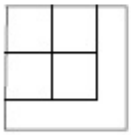

2. 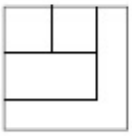

3. 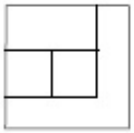

4. 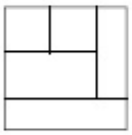

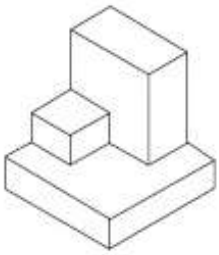

**Question Number : 67 Question Type : MCQ Option Shuffling : Yes Display Question Number : Yes Single Line Question Option : No Option Orientation : Vertical**

**Correct Marks : 4 Wrong Marks : 1**

**Options :**

1. 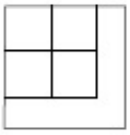

2. 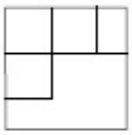

3. 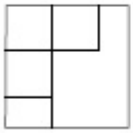

4. 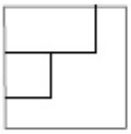

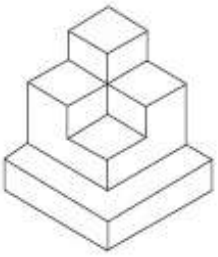

**Question Number : 68 Question Type : MCQ Option Shuffling : Yes Display Question Number : Yes Single Line Question Option : No Option Orientation : Vertical**

**Correct Marks : 4 Wrong Marks : 1**

**Options :**

1. 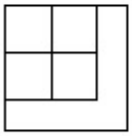

2. 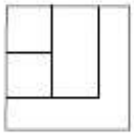

3. 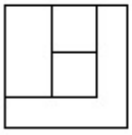

4. 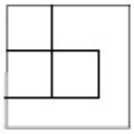

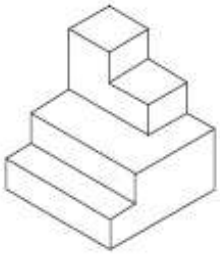

**Question Number : 69 Question Type : MCQ Option Shuffling : Yes Display Question Number : Yes Single Line Question Option : No Option Orientation : Vertical**

**Correct Marks : 4 Wrong Marks : 1**

**Options :**

1. 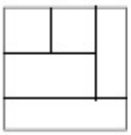

2. 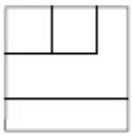

3. 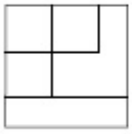

4. 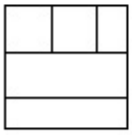

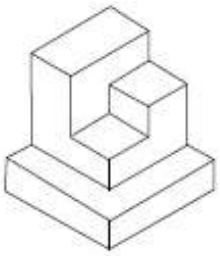

**Question Number : 70 Question Type : MCQ Option Shuffling : Yes Display Question Number : Yes Single Line Question Option : No Option Orientation : Vertical**

**Correct Marks : 4 Wrong Marks : 1**

**Options :**

1. 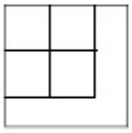

2. 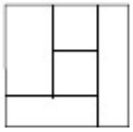

3. 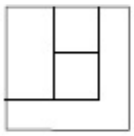

4. 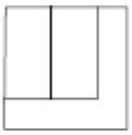

**Question Type : COMPREHENSION  Sub Question Shuffling Allowed : Yes  Group Comprehension Questions : No**

**Question Numbers : (66 to 70)**

Question Label : Comprehension

સૂચના : 3 - D આકૃતિ એક પદાર્થનું દશ્ય બાતવે છે.  જવાબ આકૃતિઓમાંથી સાચું ઉપરી દશ્ય નક્કી કરો.

**Sub questions**

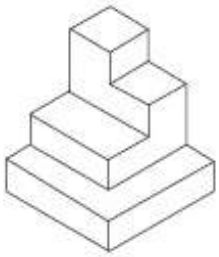

**Question Number : 66  Question Type : MCQ  Option Shuffling : Yes  Display Question Number : Yes  Single Line Question Option : No  Option Orientation : Vertical**

**Correct Marks : 4  Wrong Marks : 1**

**Options :**

1. 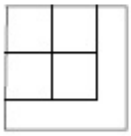

2. 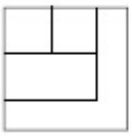

3. 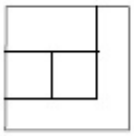

4. 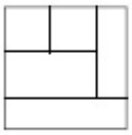

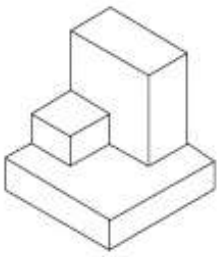

**Question Number : 67  Question Type : MCQ  Option Shuffling : Yes  Display Question Number : Yes  Single Line Question Option : No  Option Orientation : Vertical**

**Correct Marks : 4  Wrong Marks : 1**

**Options :**

1. 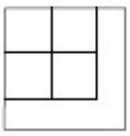

2. 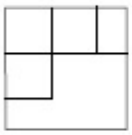

3. 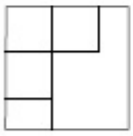

4. 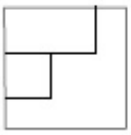

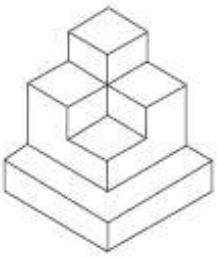

**Question Number : 68 Question Type : MCQ Option Shuffling : Yes Display Question Number : Yes Single Line Question Option : No Option Orientation : Vertical**

**Correct Marks : 4 Wrong Marks : 1**

**Options :**

1. 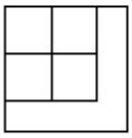

2. 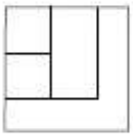

3. 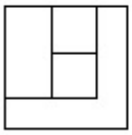

4. 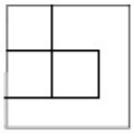

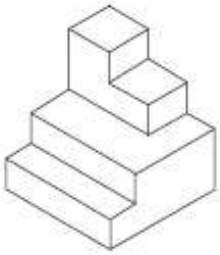

**Question Number : 69 Question Type : MCQ Option Shuffling : Yes Display Question Number : Yes Single Line Question Option : No Option Orientation : Vertical**

**Correct Marks : 4 Wrong Marks : 1**

**Options :**

1. 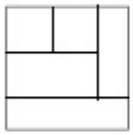

2. 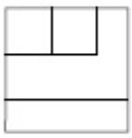

3. 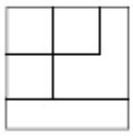

4. 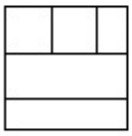

**Question Number : 70 Question Type : MCQ Option Shuffling : Yes Display Question Number : Yes Single Line Question Option : No Option Orientation : Vertical**

**Correct Marks : 4 Wrong Marks : 1**

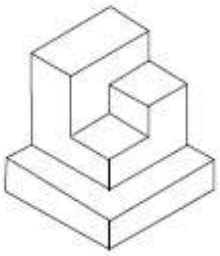

**Options :**

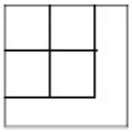

1.

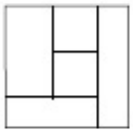

2.

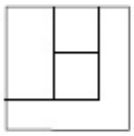

3.

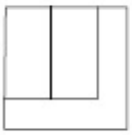

4.

**Sub-Section Number:** 7
**Sub-Section Id:** 416529514
**Question Shuffling Allowed :** Yes

**Question Type : COMPREHENSION Sub Question Shuffling Allowed : Yes Group Comprehension Questions : No**
**Question Numbers : (71 to 75)**

Question Label : Comprehension

**Directions** : The problem figure shows the top view of an object. Identify the correct elevation from amongst the answer figures looking in the direction of the arrow.

**Sub questions**

**Question Number : 71 Question Type : MCQ Option Shuffling : Yes Display Question Number : Yes Single Line Question Option : No Option Orientation : Vertical**
**Correct Marks : 4 Wrong Marks : 1**

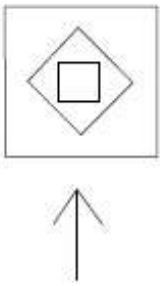

**Options :**

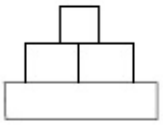

1.

2. 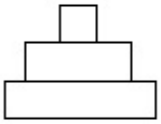

3. 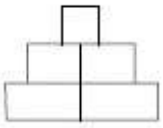

4. 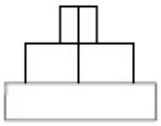

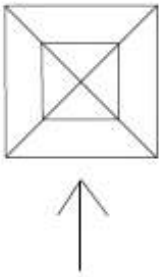

**Question Number : 72 Question Type : MCQ Option Shuffling : Yes Display Question Number : Yes Single Line Question Option : No Option Orientation : Vertical**

**Correct Marks : 4 Wrong Marks : 1**

**Options :**

1. 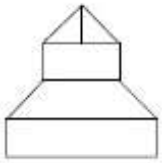

2. 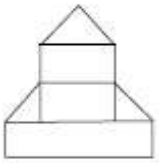

3. 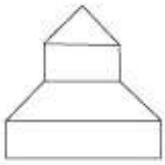

4. 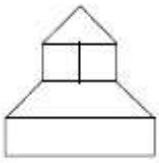

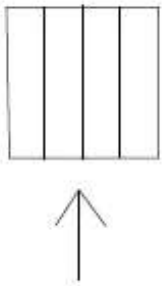

**Question Number : 73 Question Type : MCQ Option Shuffling : Yes Display Question Number : Yes Single Line Question Option : No Option Orientation : Vertical**

**Correct Marks : 4 Wrong Marks : 1**

**Options :**

1. 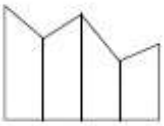

2. 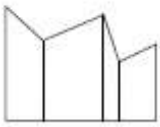

3. 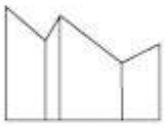

4. 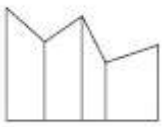

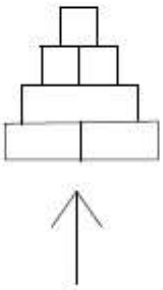

**Question Number : 74 Question Type : MCQ Option Shuffling : Yes Display Question Number : Yes Single Line Question Option : No Option Orientation : Vertical**

**Correct Marks : 4 Wrong Marks : 1**

**Options :**

1. 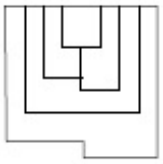

2. 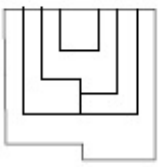

3. 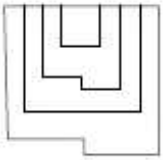

4. 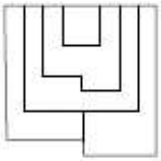

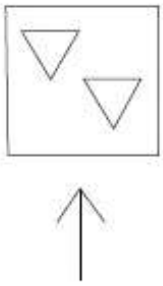

**Question Number : 75 Question Type : MCQ Option Shuffling : Yes Display Question Number : Yes Single Line Question Option : No Option Orientation : Vertical**

**Correct Marks : 4 Wrong Marks : 1**

**Options :**

1. 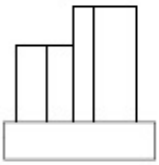

2. 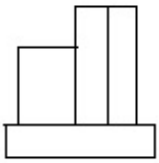

3. 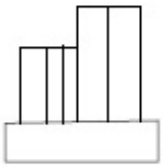

4. 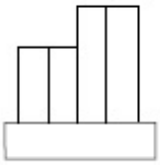

**Question Type : COMPREHENSION Sub Question Shuffling Allowed : Yes Group Comprehension Questions : No**

**Question Numbers : (71 to 75)**

Question Label : Comprehension

**निर्देश :** प्रश्न आकृति में किसी वस्तु का ऊपरी दृश्य दिखाया गया है। तीर की दिशा में देखते हुए उत्तर आकृतियों में से इसका सही सम्मुख दृश्य पहचानिये।

**Sub questions**

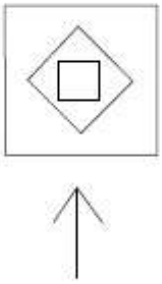

**Question Number : 71 Question Type : MCQ Option Shuffling : Yes Display Question Number : Yes Single Line Question Option : No Option Orientation : Vertical**

**Correct Marks : 4 Wrong Marks : 1**

**Options :**

1. 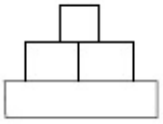

2. 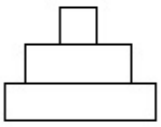

3. 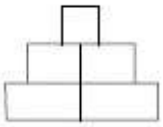

4. 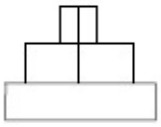

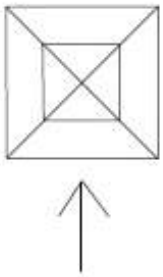

**Question Number : 72 Question Type : MCQ Option Shuffling : Yes Display Question Number : Yes Single Line Question Option : No Option Orientation : Vertical**

**Correct Marks : 4 Wrong Marks : 1**

**Options :**

1. 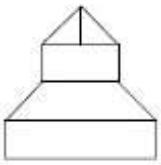

2. 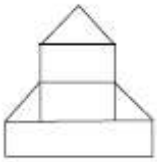

3. 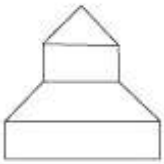

4. 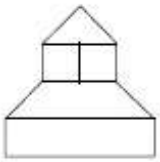

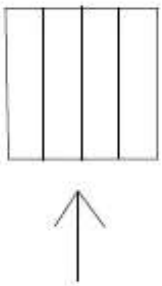

**Question Number : 73 Question Type : MCQ Option Shuffling : Yes Display Question Number : Yes Single Line Question Option : No Option Orientation : Vertical**

**Correct Marks : 4 Wrong Marks : 1**

**Options :**

1. 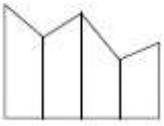

2. 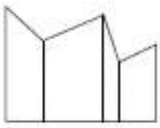

3. 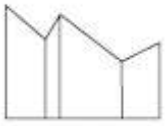

4. 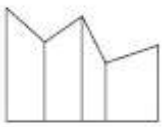

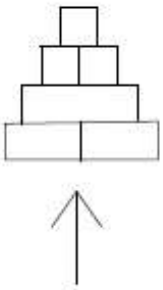

**Question Number : 74 Question Type : MCQ Option Shuffling : Yes Display Question Number : Yes Single Line Question Option : No Option Orientation : Vertical**

**Correct Marks : 4 Wrong Marks : 1**

**Options :**

1. 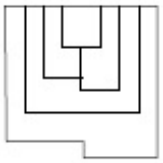

2. 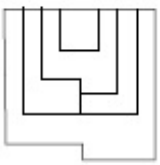

3. 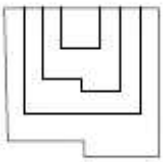

4. 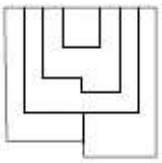

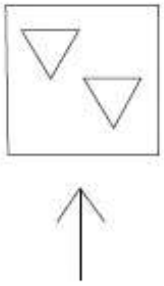

**Question Number : 75 Question Type : MCQ Option Shuffling : Yes Display Question Number : Yes Single Line Question Option : No Option Orientation : Vertical**

**Correct Marks : 4 Wrong Marks : 1**

**Options :**

1. 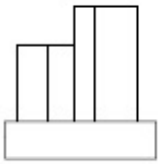

2. 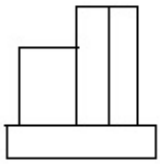

3. 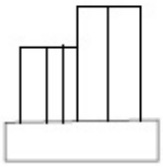

4. 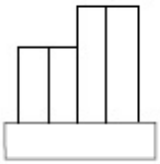

**Question Type : COMPREHENSION  Sub Question Shuffling Allowed : Yes  Group Comprehension Questions : No**
**Question Numbers : (71 to 75)**
Question Label : Comprehension

સૂચના : પ્રશ્ન આકૃતિ એક પદાર્થનું ઉપરી દશ્ય બતાવે છે.  તીરની દિશામાં જોતા મળતું સાચું ઉન્નત દશ્ય (elevation) જવાબ આકૃતિઓમાંથી નક્કી કરો.

**Sub questions**

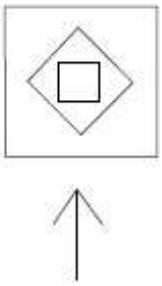

**Question Number : 71  Question Type : MCQ  Option Shuffling : Yes  Display Question Number : Yes  Single Line Question Option : No  Option Orientation : Vertical**
**Correct Marks : 4  Wrong Marks : 1**

**Options :**

1. 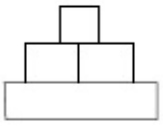

2. 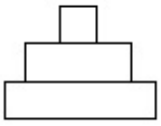

3. 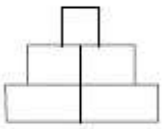

4. 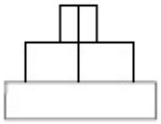

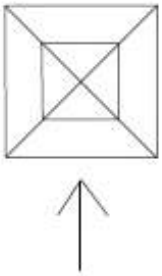

**Question Number : 72 Question Type : MCQ Option Shuffling : Yes Display Question Number : Yes Single Line Question Option : No Option Orientation : Vertical**

**Correct Marks : 4 Wrong Marks : 1**

**Options :**

1. 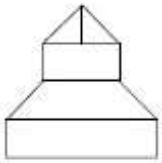

2. 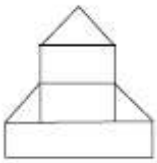

3. 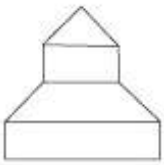

4. 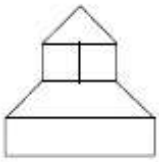

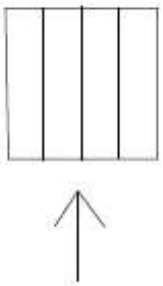

**Question Number : 73 Question Type : MCQ Option Shuffling : Yes Display Question Number : Yes Single Line Question Option : No Option Orientation : Vertical**

**Correct Marks : 4 Wrong Marks : 1**

**Options :**

1. 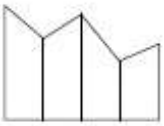

2. 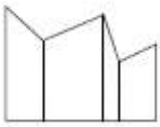

3. 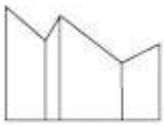

4. 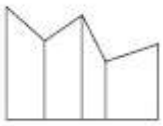

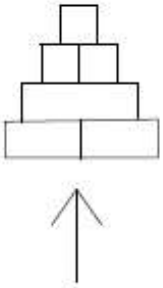

**Question Number : 74 Question Type : MCQ Option Shuffling : Yes Display Question Number : Yes Single Line Question Option : No Option Orientation : Vertical**

**Correct Marks : 4 Wrong Marks : 1**

**Options :**

1. 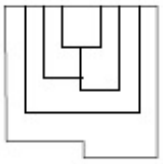

2. 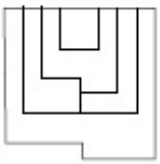

3. 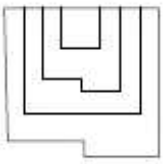

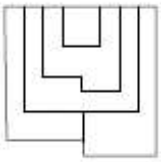

4.

**Question Number : 75 Question Type : MCQ Option Shuffling : Yes Display Question Number : Yes Single Line Question Option : No Option Orientation : Vertical**

**Correct Marks : 4 Wrong Marks : 1**

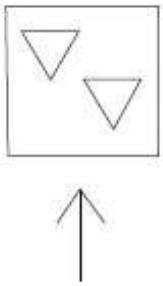

**Options :**

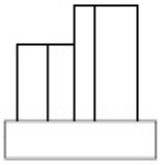

1.

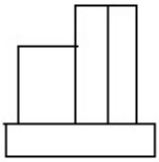

2.

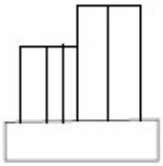

3.

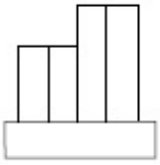

4.

| | |
|---|---|
| **Sub-Section Number:** | 8 |
| **Sub-Section Id:** | 416529515 |
| **Question Shuffling Allowed :** | Yes |

**Question Type : COMPREHENSION Sub Question Shuffling Allowed : Yes Group Comprehension Questions : No**

**Question Numbers : (76 to 80)**

Question Label : Comprehension

**Directions** : The 3D figure shows the view of an object. Identify the correct side view in the direction of the arrow, from amongst the answer figures.

**Sub questions**

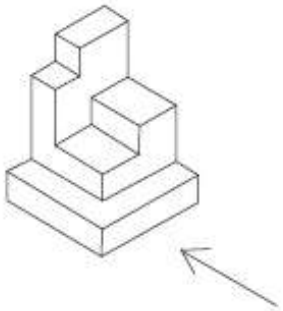

**Question Number : 76 Question Type : MCQ Option Shuffling : Yes Display Question Number : Yes Single Line Question Option : No Option Orientation : Vertical**

**Correct Marks : 4 Wrong Marks : 1**

**Options :**

1. 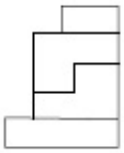

2. 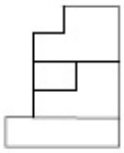

3. 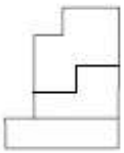

4. 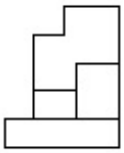

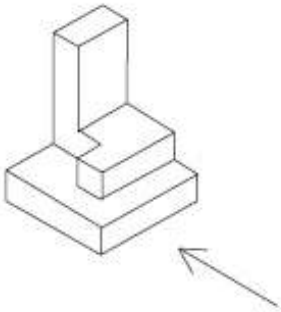

**Question Number : 77 Question Type : MCQ Option Shuffling : Yes Display Question Number : Yes Single Line Question Option : No Option Orientation : Vertical**

**Correct Marks : 4 Wrong Marks : 1**

**Options :**

1. 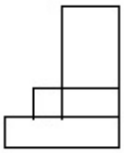

2. 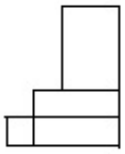

3. 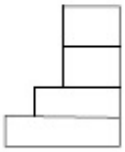

4. 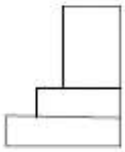

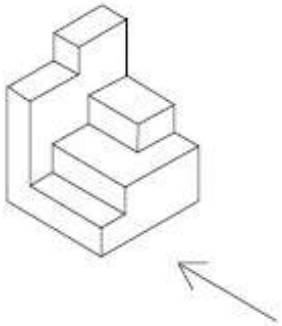

**Question Number : 78 Question Type : MCQ Option Shuffling : Yes Display Question Number : Yes Single Line Question Option : No Option Orientation : Vertical**

**Correct Marks : 4 Wrong Marks : 1**

**Options :**

1. 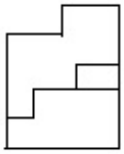

2. 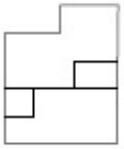

3. 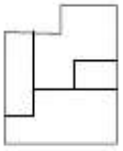

4. 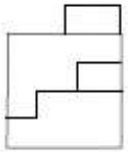

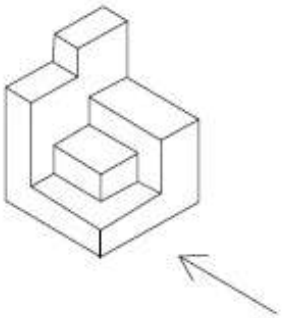

**Question Number : 79 Question Type : MCQ Option Shuffling : Yes Display Question Number : Yes Single Line Question Option : No Option Orientation : Vertical**

**Correct Marks : 4  Wrong Marks : 1**

**Options :**

1. 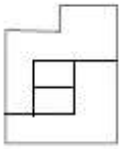

2. 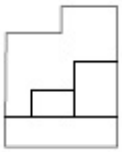

3. 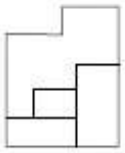

4. 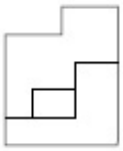

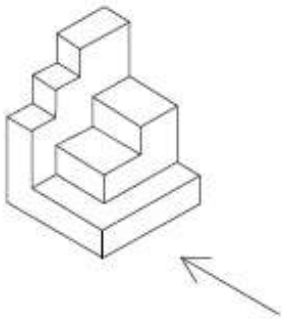

**Question Number : 80  Question Type : MCQ  Option Shuffling : Yes  Display Question Number : Yes  Single Line Question Option : No  Option Orientation : Vertical**

**Correct Marks : 4  Wrong Marks : 1**

**Options :**

1. 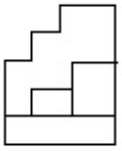

2. 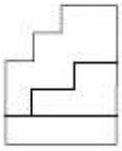

3. 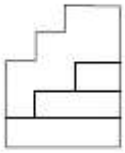

4. 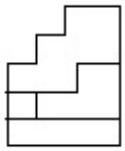

**Question Type : COMPREHENSION  Sub Question Shuffling Allowed : Yes  Group Comprehension Questions : No**
**Question Numbers : (76 to 80)**
Question Label : Comprehension

**निर्देश :** 3D प्रश्न आकृति में एक वस्तु के एक दृश्य को दिखाया गया है। तीर की दिशा में देखते हुए, इसके पार्श्व दृश्य को उत्तर आकृतियों में से पहचानिये।

**Sub questions**

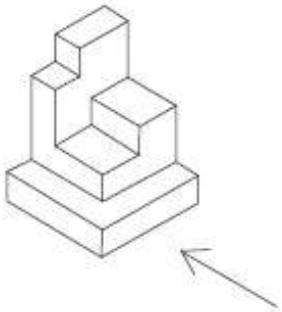

**Question Number : 76  Question Type : MCQ  Option Shuffling : Yes  Display Question Number : Yes  Single Line Question Option : No  Option Orientation : Vertical**
**Correct Marks : 4  Wrong Marks : 1**

**Options :**

1. 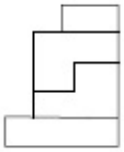

2. 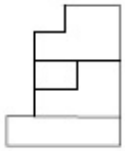

3. 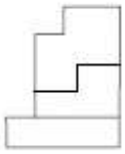

4. 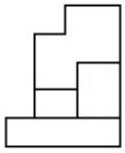

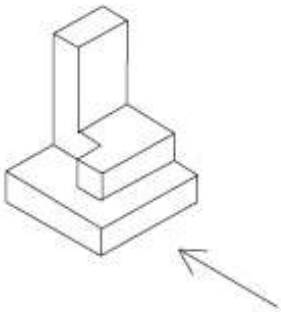

**Question Number : 77 Question Type : MCQ Option Shuffling : Yes Display Question Number : Yes Single Line Question Option : No Option Orientation : Vertical**

**Correct Marks : 4 Wrong Marks : 1**

**Options :**

1. 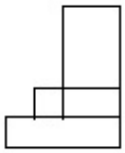

2. 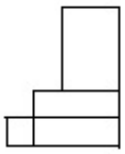

3. 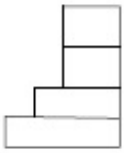

4. 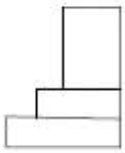

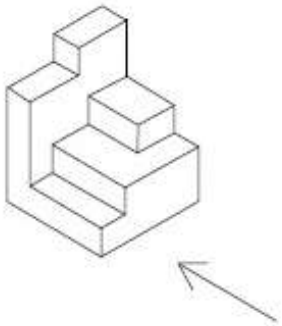

**Question Number : 78 Question Type : MCQ Option Shuffling : Yes Display Question Number : Yes Single Line Question Option : No Option Orientation : Vertical**

**Correct Marks : 4 Wrong Marks : 1**

**Options :**

1. 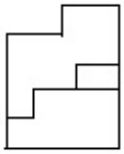

2. 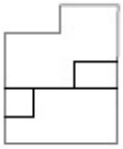

3. 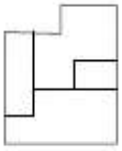

4. 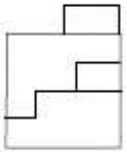

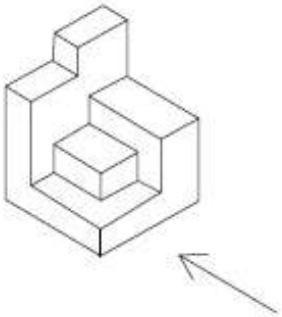

**Question Number : 79 Question Type : MCQ Option Shuffling : Yes Display Question Number : Yes Single Line Question Option : No Option Orientation : Vertical**

**Correct Marks : 4 Wrong Marks : 1**

**Options :**

1. 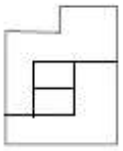

2. 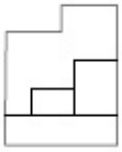

3. 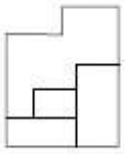

4. 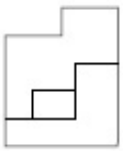

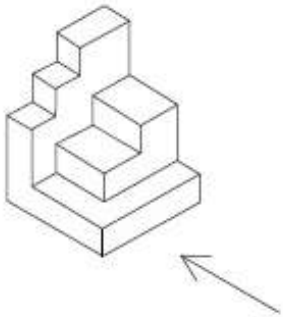

**Question Number : 80 Question Type : MCQ Option Shuffling : Yes Display Question Number : Yes Single Line Question Option : No Option Orientation : Vertical**

**Correct Marks : 4 Wrong Marks : 1**

**Options :**

1. 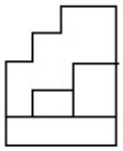

2. 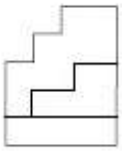

3. 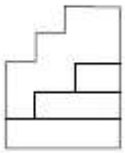

4. 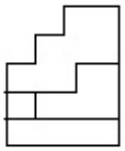

**Question Type : COMPREHENSION Sub Question Shuffling Allowed : Yes Group Comprehension Questions : No**

**Question Numbers : (76 to 80)**

Question Label : Comprehension

સૂચના : 3 - D આકૃતિ એક પદાર્થનું દશ્ય બતાવે છે. તીરની દિશામાં જોતાં મળતું સાચું પાર્શ્વ દશ્ય (side view) જવાબ આકૃતિમાંથી નક્કી કરો.

**Sub questions**

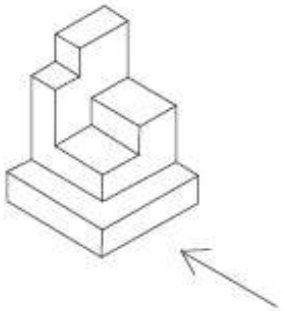

**Question Number : 76 Question Type : MCQ Option Shuffling : Yes Display Question Number : Yes Single Line Question Option : No Option Orientation : Vertical**

**Correct Marks : 4 Wrong Marks : 1**

**Options :**

1. 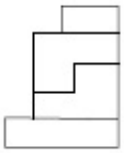

2. 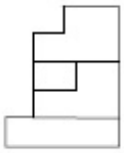

3. 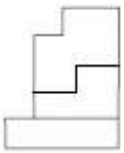

4. 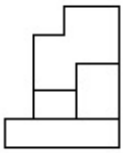

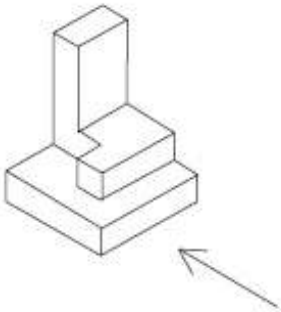

**Question Number : 77 Question Type : MCQ Option Shuffling : Yes Display Question Number : Yes Single Line Question Option : No Option Orientation : Vertical**

**Correct Marks : 4 Wrong Marks : 1**

**Options :**

1. 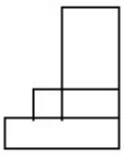

2. 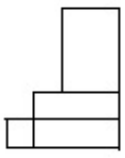

3. 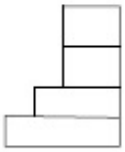

4. 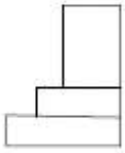

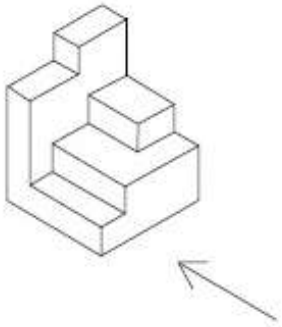

**Question Number : 78 Question Type : MCQ Option Shuffling : Yes Display Question Number : Yes Single Line Question Option : No Option Orientation : Vertical**

**Correct Marks : 4 Wrong Marks : 1**

**Options :**

1. 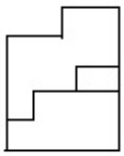

2. 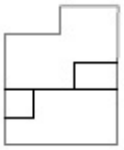

3. 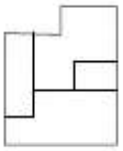

4. 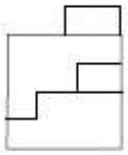

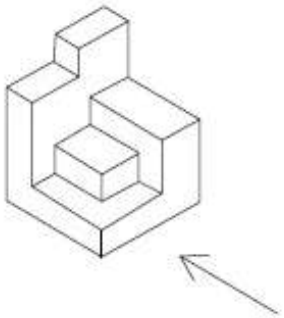

**Question Number : 79 Question Type : MCQ Option Shuffling : Yes Display Question Number : Yes Single Line Question Option : No Option Orientation : Vertical**

**Correct Marks : 4 Wrong Marks : 1**

**Options :**

1. 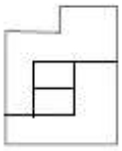

2. 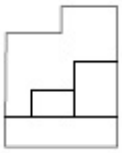

3. 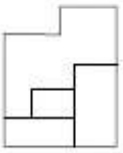

4. 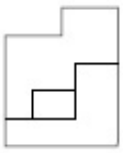

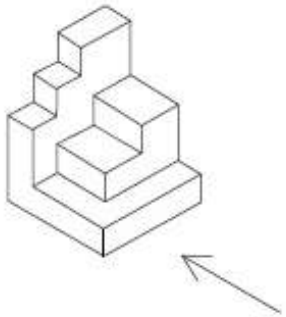

**Question Number : 80 Question Type : MCQ Option Shuffling : Yes Display Question Number : Yes Single Line Question Option : No Option Orientation : Vertical**

**Correct Marks : 4 Wrong Marks : 1**

**Options :**

1. 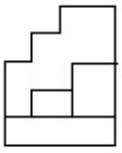

2. 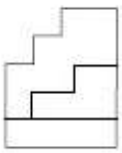

3. 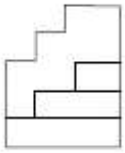

4. 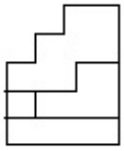

Drawing

| | |
|---|---|
| **Section Id :** | 416529345 |
| **Section Number :** | 3 |
| **Section type :** | Offline |
| **Mandatory or Optional:** | Mandatory |
| **Number of Questions:** | 3 |
| **Number of Questions to be attempted:** | 3 |
| **Section Marks:** | 70 |
| **Display Number Panel:** | Yes |
| **Group All Questions:** | No |

| | |
|---|---|
| **Sub-Section Number:** | 1 |
| **Sub-Section Id:** | 416529516 |
| **Question Shuffling Allowed :** | No |

**Question Number : 81 Question Type : SUBJECTIVE Display Question Number : Yes**
**Correct Marks : 20**

In the space provided in the answer sheet for this question, draw margin lines to form a frame. In this frame create an aesthetic composition using only cylinders and cubes. These can be of any size and may be placed separate, overlapping or within each other. The idea is to produce an aesthetic and visually exciting composition of these shapes in the frame without making it represent any realistic form like house face etc. These shapes and the other spaces should be filled with some colors of your choice so that the visual quality of the composition is enhanced. **20 marks**

**Question Number : 81 Question Type : SUBJECTIVE Display Question Number : Yes**
**Correct Marks : 20**

इस प्रश्न के लिए उत्तर पत्रक में प्रदान की गई जगह में, फ्रेम बनाने के लिए मार्जिन लाइनों को खींचे। इस फ्रेम में केवल सिलेंडर और घनक्षेत्रों (क्यूब्स) का उपयोग कर एक सौंदर्य रचना बनानी है। ये आकार किसी भी आकार के हो सकते हैं और इन्हें एक दूसरे के भीतर, अलग-अलग, अतिव्यापी रखा जा सकता है। इसके पीछे विचार यह है कि फ्रेम में इन आकृतियों की एक सौंदर्य और नेत्र रोमांचक रचना का निर्माण करना है, बिना किसी यथार्थवादी रूप जैसे घर चेहरे आदि का प्रतिनिधित्व करना। इन आकृतियों और अन्य स्थानों को अपनी पसंद के कुछ रंगों से भरा होना चाहिए ताकि रचना की गुणवत्ता को बढ़ाया जा सके। **20 अंक**

**Question Number : 81 Question Type : SUBJECTIVE Display Question Number : Yes Correct Marks : 20**

આ પ્રશ્નનાં જવાબ માટે ઉત્તરવહીમાં આપવામાં આવેલ જગ્યામાં ફ્રેમ બનાવવા માટે હાંસિયા-રેખાઓ દોરો. ફક્ત નળાકાર અને ઘનોનો ઉપયોગ કરી આ ફ્રેમમાં સુંદર સંયોજનની રચના કરો. આ ગમે તે કદનાં અને જૂદા, એક-બીજા ઉપર ફેલાયેલ કે એક બીજાથી અંદર હોઈ શકે છે. ઘર કે ચહેરા જેવા વાસ્તવિક રૂપનાં નિરૂપણ ન થાય તે રીતે સુંદર અને જોવામાં રોમાંચકારી લાગે તેવા સંયોજનનું નિર્માણ કરવાનો ખ્યાલ છે. આકારો અને અવકાશ ને તમારા મન ગમતાં રંગોથી ભરો કે જેથી સંયોજનની દૃશ્ય ગુણવત્તામાં વધારો થાય. **20 ગુણ**

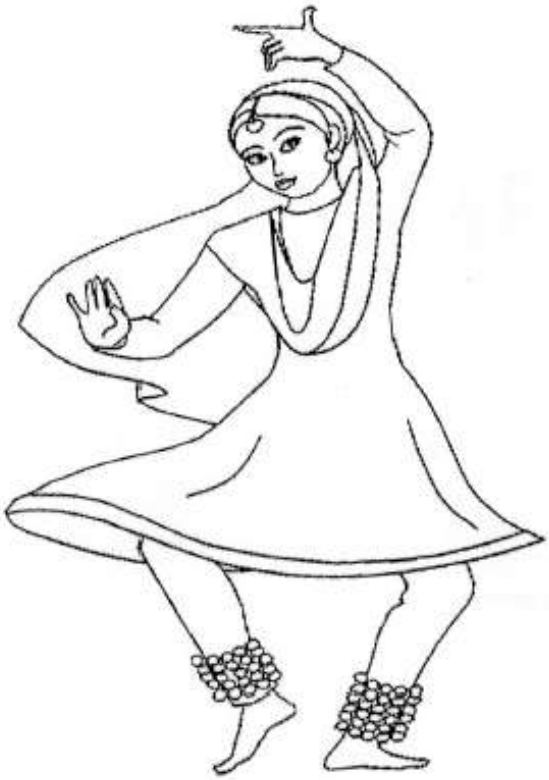

**Question Number : 82 Question Type : SUBJECTIVE Display Question Number : Yes Correct Marks : 20**

Copy the graphic image shown in the space provided for the answer of this question. Credit will be given to the exactness of your answer. **20 marks**

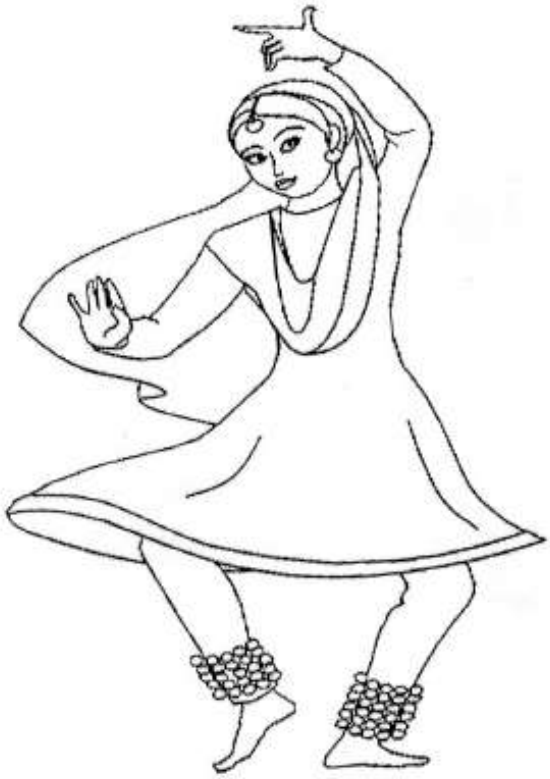

**Question Number : 82 Question Type : SUBJECTIVE Display Question Number : Yes Correct Marks : 20**

इस प्रश्न के उत्तर के लिए प्रदान की गई जगह में दिखाए गए ग्राफिक चित्र की प्रतिलिपि बनाएँ। आपके उत्तर की सटीकता को श्रेय दिया जाएगा। **20 अंक**

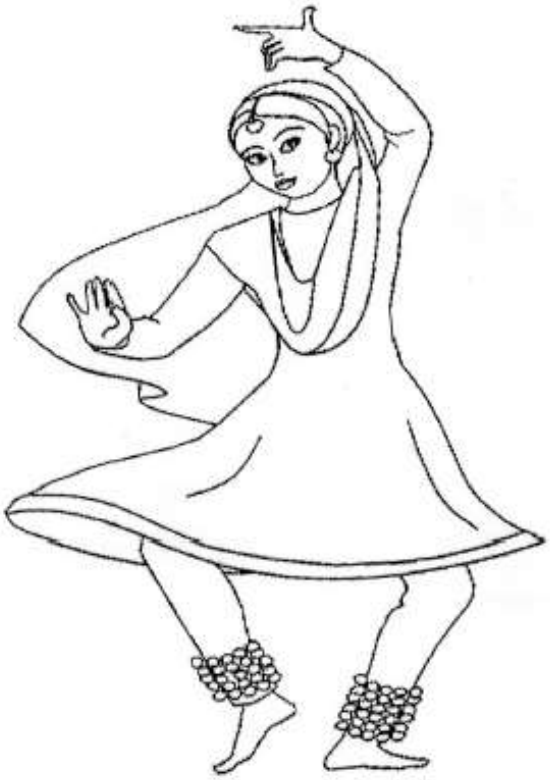

**Question Number : 82 Question Type : SUBJECTIVE Display Question Number : Yes**
**Correct Marks : 20**

ગ્રાફિક ચિત્રની આ પ્રશ્નનાં જવાબ માટે આપવામાં આવેલ જગ્યામાં નકલ કરો. જવાબની સચોટતા મુજબ ક્રેડીટ આપવામાં આવશે. 20 ગુણ

| | |
|---|---|
| **Sub-Section Number:** | 2 |
| **Sub-Section Id:** | 416529517 |
| **Question Shuffling Allowed :** | No |

**Question Number : 83 Question Type : SUBJECTIVE Display Question Number : Yes**
**Correct Marks : 30**

In the space provided for the answer of this question attempt any ONE of the following : **30 marks**

Design and draw an appropriate pattern for a bed cover for a girls room. Color or shade it to enhance its visual quality.

**OR**

Draw an imaginary picture of a restaurant.

**OR**

Draw from imagination a picture of an Indian leader.

**Question Number : 83 Question Type : SUBJECTIVE Display Question Number : Yes**
**Correct Marks : 30**

इस प्रश्न के उत्तर के लिए दिए गए स्थान में निम्नलिखित में से किसी एक का प्रयास करें : 30 अंक

लड़कियों के कमरे के लिए बेड कवर के लिए एक उपयुक्त पैटर्न डिज़ाइन और चित्रित करें। इसकी दृश्य गुणवत्ता बढ़ाने के लिए इसे रंग या छाया दें।

या

एक रेस्तरां की एक काल्पनिक तस्वीर चित्रित करें।

या

भारतीय नेता की तस्वीर कल्पना से चित्रित करें।

**Question Number : 83 Question Type : SUBJECTIVE Display Question Number : Yes Correct Marks : 30**

આ પ્રશ્નનાં ઉત્તર માટે આપવામાં આવેલ જગ્યામાં નીચેનામાંથી ગમે તે એક નો જવાબ આપો. 30 ગુણ

છોકરીનાં ઓરડાનાં બેડ-કવર ની યોગ્ય ભાત (pattern) ડિઝાઈન કરો અને દોરો.

અથવા

રેસ્ટોરાંનું કાલ્પનિક ચિત્ર દોરો.

અથવા

કલ્પના ઉપર આધારિત ભારતીય નેતાનું ચિત્ર દોરો.